SPECIMEN MATERIAL

GCSE
FOOD PREPARATION AND NUTRITION
8585

Specimen 2015 Morning Time allowed: 1 hour 45 minutes

Materials

For this paper you must have:
- a black pen
- a pencil.

Instructions
- Use black ink or black ball-point pen.
- Fill in the boxes at the bottom of this page.
- Answer **all** questions.
- You must answer the questions in the spaces provided. Do not write outside the box around each page or on blank pages.
- Do all rough work in this answer book. Cross through any work you do not want to be marked.

Information
- The marks for questions are shown in brackets.
- The maximum mark for this paper is 100.
- You are reminded of the need for good English and clear presentation in your answers.

Please write clearly, in block capitals, to allow character computer recognition.

Centre number ☐☐☐☐☐ Candidate number ☐☐☐☐

Surname ☐☐☐☐☐☐☐☐☐☐☐☐☐☐☐☐☐☐☐☐☐☐☐☐☐☐

Forename(s) ☐☐☐☐☐☐☐☐☐☐☐☐☐☐☐☐☐☐☐☐☐☐☐☐☐☐

Candidate signature _____

Code 8585

Section A consists of multiple choice questions.
There are 20 marks available.

Answer all questions.

For each question you should shade in **one** box.
An example is shown below.

Which food is high in protein?

A Cabbage ⬭

B Cheese ⬬

C Oranges ⬭

D Cucumber ⬭

Question 1 is about food, nutrition and health and relates to the snacks shown below.

This source has been removed due to third-party copyright restrictions.

Question 1

This source has been removed due to third-party copyright restrictions.

Question 2 is about food safety.

2 . 1 The correct temperature for a domestic freezer is:

A 0°C ⬭

B -5°C ⬭

C -10°C ⬭

D -18°C ⬭

[1 mark]

2 . 2 Which **one** of the following gives the correct storage conditions for uncooked meat in the refrigerator?

A Covered on the top shelf ⬭

B Uncovered on the top shelf ⬭

C Covered on the bottom shelf ⬭

D Uncovered on the bottom shelf ⬭

[1 mark]

2 . 3 Which one of the following is a true statement?

A Most bacteria become active when food is defrosted ⬭

B Most bacteria are inactive when food is defrosted ⬭

C Most bacteria multiply when food is frozen ⬭

D Most bacteria are killed when food is frozen ⬭

[1 mark]

2 . 4 Which **one** of the following is a true statement?

A Most high risk foods are low in protein and high in moisture ⬭

B Most high risk foods are low in protein and dry ⬭

C Most high risk foods are high in protein and high in moisture ⬭

D Most high risk foods are high in protein and dry ⬭

[1 mark]

Question 3 is about food science and bread making.

3 . 1 Which **one** of the following is a true statement?

A Gluten is the starch in flour ⬭

B Gluten is the protein in flour ⬭

C Gluten is the fibre in flour ⬭

D Gluten is the fat in flour ⬭

[1 mark]

3 . 2 Which type of flour has the highest gluten content?

A Cornflour ⬭

B Rice flour ⬭

C Self-raising flour ⬭

D Strong plain flour ⬭

[1 mark]

3 . 3 Complete this sentence:
The main function of salt in bread making is:

A to improve flavour ⬭

B to add colour ⬭

C to weaken the gluten ⬭

D to feed the yeast ⬭

[1 mark]

3 . 4 When making bread, which gas is released when the yeast is activated?

A Oxygen ⬭

B Carbon dioxide ⬭

C Hydrogen ⬭

D Sulphur dioxide ⬭

[1 mark]

Question 4 is about food provenance.

4 . 1 Which **one** of the following is a **primary source** of food?

A Vegetable oil ⬭

B Wheat ⬭

C Jam ⬭

D Butter ⬭

[1 mark]

4 . 2 Which **one** of the following is an example of the secondary processing of food?

A Strawberries ⬭

B Nuts ⬭

C Cheese ⬭

D Carrots ⬭

[1 mark]

4 . 3 Fruit and vegetables that are produced without the use of artificial fertilisers are called

A free range. ⬭

B fortified. ⬭

C genetically modified. ⬭

D organic. ⬭

[1 mark]

4 . 4 Identify **one** food below that would display a ‘Use by’ date?

A Carton of UHT milk ⬭

B Can of sliced peaches ⬭

C Tub of fresh prawn salad ⬭

D Bar of chocolate ⬭

[1 mark]

Question 5 is about food choices.

5 . 1 Which **one** of the following food groups is linked to lactose intolerance?

A Cereal foods ⬭

B Vegetables ⬭

C Dairy foods ⬭

D Sugary foods ⬭

[1 mark]

5 . 2 Which **one** of the following must be included on a food label by law?

A A picture of the food ⬭

B Weight ⬭

C Bar code ⬭

D Price ⬭

[1 mark]

5 . 3 Which **one** of the following foods is classed as a major food allergen?

A Onions ⬭

B Chicken ⬭

C Bananas ⬭

D Almonds ⬭

[1 mark]

5 . 4 When carrying out a tasting panel which **one** of these tests will find 'the odd one out'?

A Ranking test ⬭

B Rating test ⬭

C Difference test ⬭

D Profiling test ⬭

[1 mark]

DO NOT WRITE ON THIS PAGE

Section B

Answer all questions in this section. There are 80 marks available.

Question 6 is about diet, nutrition and health.

Joe is an active 7 year old.
He takes a packed lunch to school each day.

Today Joe takes the following packed lunch:

Cheddar cheese slice on buttered white bread.
Salt and vinegar crisps
A chocolate biscuit
A high sugar, sweet orange drink

6 . 1 Explain how the macronutrient content of the packed lunch provides Joe with energy.

[6 marks]

6 . 2 Childhood obesity is increasing in Britain and has been linked to an unhealthy diet.
Assess the various factors which contribute to childhood obesity and explain how an unhealthy diet in childhood may put future health at risk.

[12 marks]

6 . 3 Describe a breakfast that would supply the micronutrients needed for good dental health in young children.
Give reasons for your choice.

[6 marks]

6 . 4 All life stages have different nutritional needs.

Describe the different nutritional needs to be considered when planning meals for:

[2 x 4 marks]

Teenagers

The Elderly

Question 7 is about cooking food.

The information below shows a recipe for a batch of vegetarian burgers.

Vegetarian burgers

This source has been removed due to third-party copyright restrictions.

Other information:

Not suitable for vegans.

Ingredients:

Sunflower oil for shallow frying
1 small onion, finely chopped
1 garlic clove, crushed
400g can chickpeas
1 tsp ground cumin
1 tsp fresh coriander
1 tsp fresh parsley
1 egg, beaten

Method:

1. Shallow fry the onion and garlic.
2. Mix all ingredients together in a food processor.
3. Shape into 6 balls
4. Flatten into burgers
5. Brush with a little oil.
6. Grill burgers for 4 minutes on each side

Using the information above, answer the following questions.

7 . 1 Which herbs and spices are used in this recipe? Give **one** example of each.

[2 marks]

Herb _____

Spice _____

7 . 2 Explain why this dish is not suitable for vegans.

[2 marks]

7 . 3 Explain how heat is transferred in:

[2 x3 marks]

Step 1: Shallow fry the onion and garlic.

Step 6: Grill the burgers for 4 minutes on each side.

7 . 4 The table below shows dishes that use eggs as an ingredient.
For each dish name and describe **one** function of the eggs.

Do not repeat the function or the example given.

[2 x 3 marks]

Dishes	**Name and describe one function of the eggs.**
Vegetable pasty This source has been removed due to third-party copyright restrictions.	Function: Glazing Description: Brushing beaten egg over the surface of the dish. This will seal the surface and give a brown colour during cooking. Will also give a shiny, golden finish.
Lemon meringue pie This source has been removed due to third-party copyright restrictions.	Function…… Description …….. ……... …….. ……... ……... ……...
Fishcakes This source has been removed due to third-party copyright restrictions.	Function.…….. Description……. …….. ……... ……... ……... ……...

Question 8 is about food provenance.

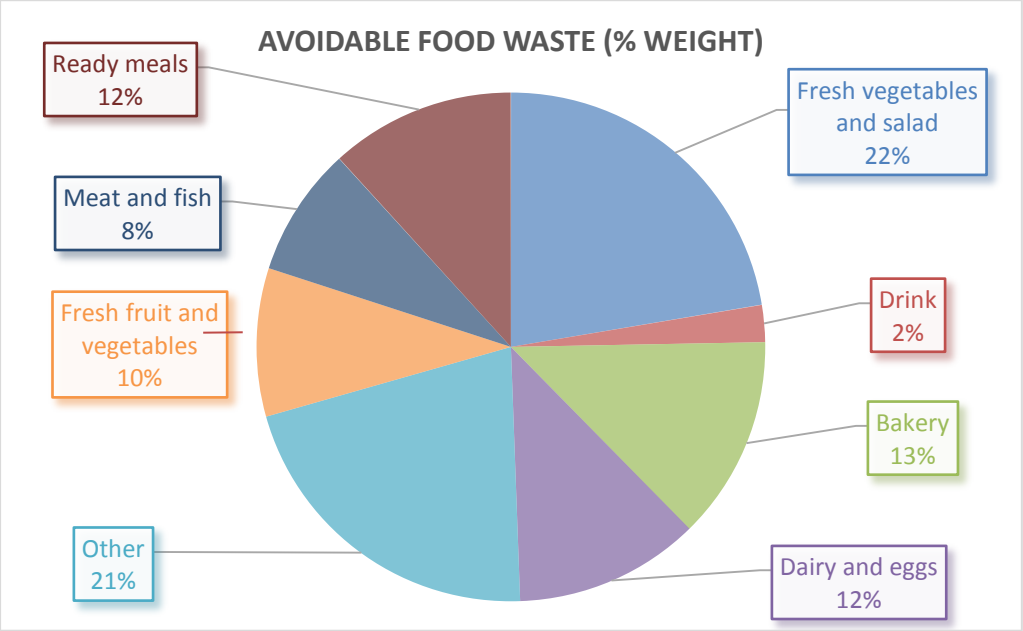

The chart below shows avoidable household food waste in 2012.

8 . 1 Using examples of seasonal foods from the chart above, suggest ways in which families can reduce food wastage when buying, preparing and cooking food.

[10 marks]

8 . 2 What are the advantages of buying locally produced foods?

(4 marks)

Question 9 is about understanding recipes.

Information about two soups is given below.

You should use this information when answering the question that follows.

Ingredients in quantity order		Nutrients per 200ml serving							
		Energy kcal	Protein g	Carbohydrates g	Unsaturated fat g	Saturated fat g	Dietary fibre g	Sugar g	Salt g
Soup A Leek, potato and bacon soup	leeks potatoes bacon onion stock cube double cream butter	541	14.4	58.0	29.5	15.3	8.8	3.43	2.46
Soup B Minted pea and potato soup	peas potatoes (skin left on) fresh vegetable stock mint sunflower oil	461	19.9	72.0	12.3	1.4	10.8	5.2	0.86

9 With reference to the ingredients and nutrient content of each of the soups, evaluate the suitability of these soups for people with Coronary Heart Disease (CHD).
Give justified reasons for your choice.

[8 marks]

Question 10 is about food preparation and food safety.

1 0 . 1 The table below shows some problems seen when food is prepared. Complete the table to show two different causes of each problem.

[2 x 2 marks]

Problem	Causes
Choux pastry éclairs are flat after baking	Cause 1…… …… ……..... ……..... Cause 2 ……... …… ……..... ……
The oil and vinegar separate when making mayonnaise.	Cause 1…… …….. ……..... ……..... Cause 2 …….. …… …… ……

Question 10 continued

1 0 . 2 Explain in detail how a temperature probe is used to check that cooked food is safe to eat.

[6 marks]

END OF QUESTIONS

DO NOT WRITE ON THIS PAGE

DO NOT WRITE ON THIS PAGE

DO NOT WRITE ON THIS PAGE