AS and A-level Physics practicals: Equipment set up

Practical 5: Determination of resistivity of a wire using a micrometer, ammeter and voltmeter

V1.0 – September 2016

Contribution from Marcin Poblocki, Senior Physics Technician at Manchester Grammar School

Copyright © AQA and its licensors. All rights reserved.

The circuit set up as in the diagram

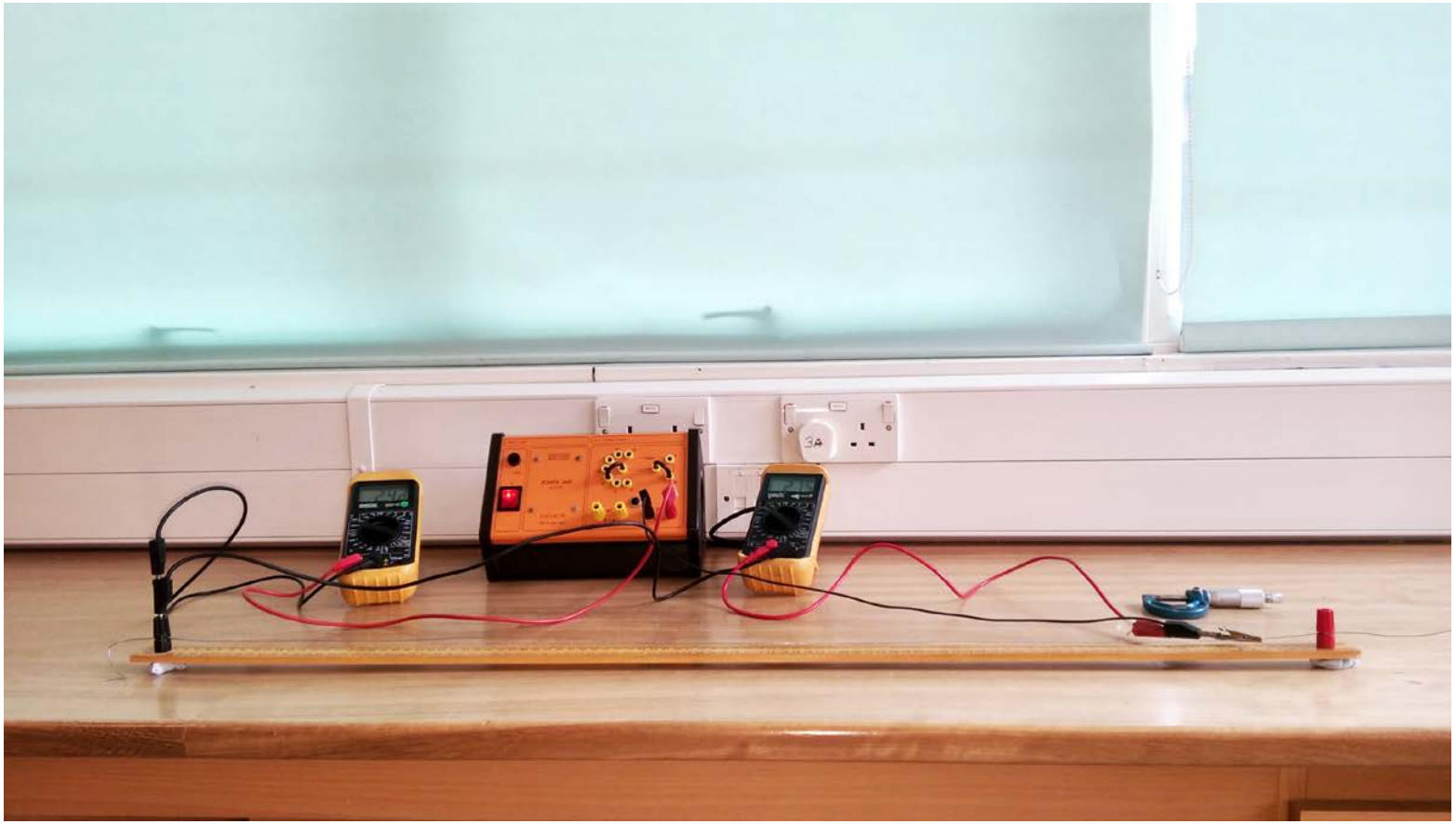

Copyright © AQA and its licensors. All rights reserved.

After setting the voltage and measuring the current...

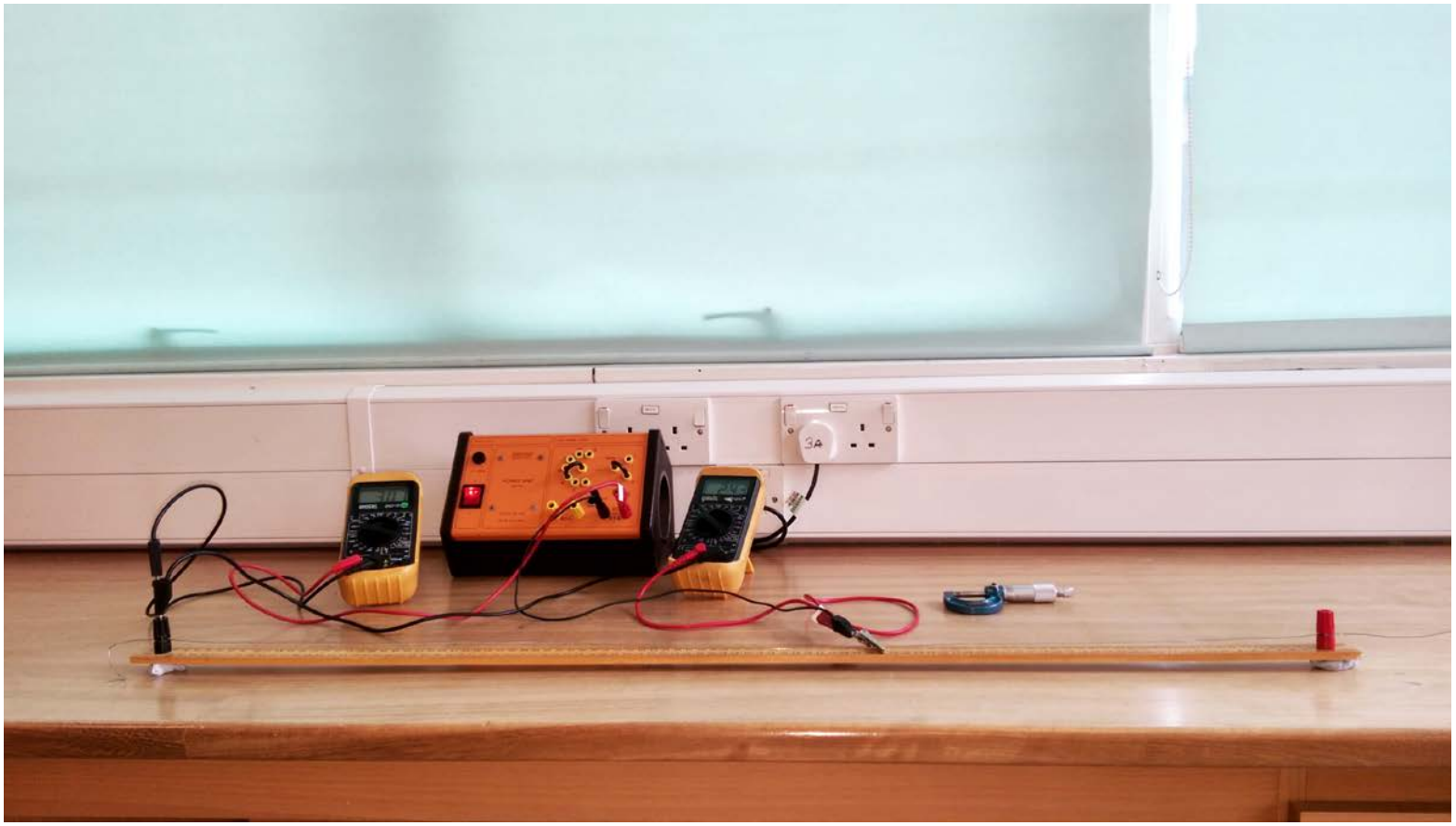

Copyright © AQA and its licensors. All rights reserved.

AQA

...repeat the procedure for different lengths

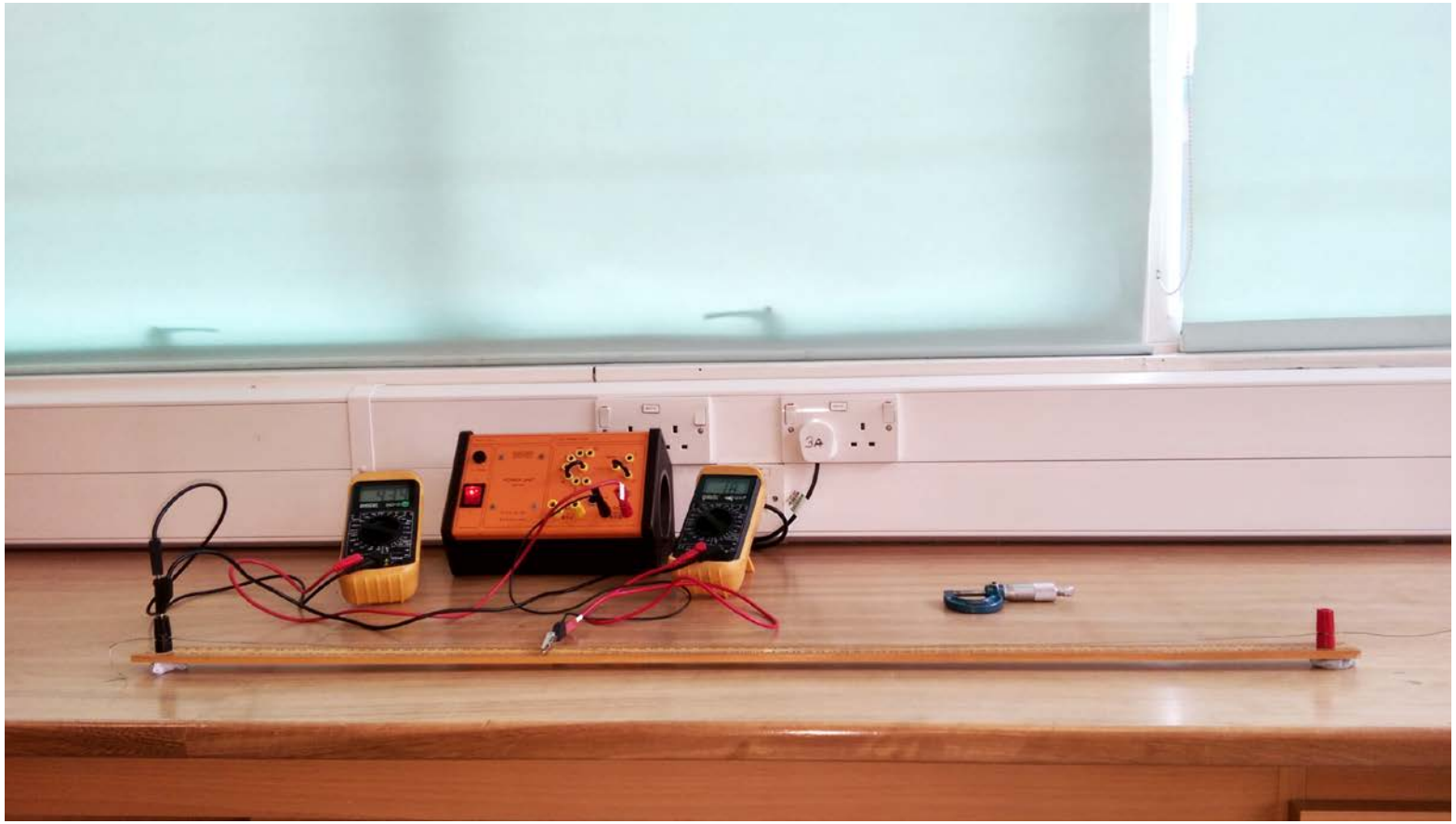

Copyright © AQA and its licensors. All rights reserved.

A view from above the circuit

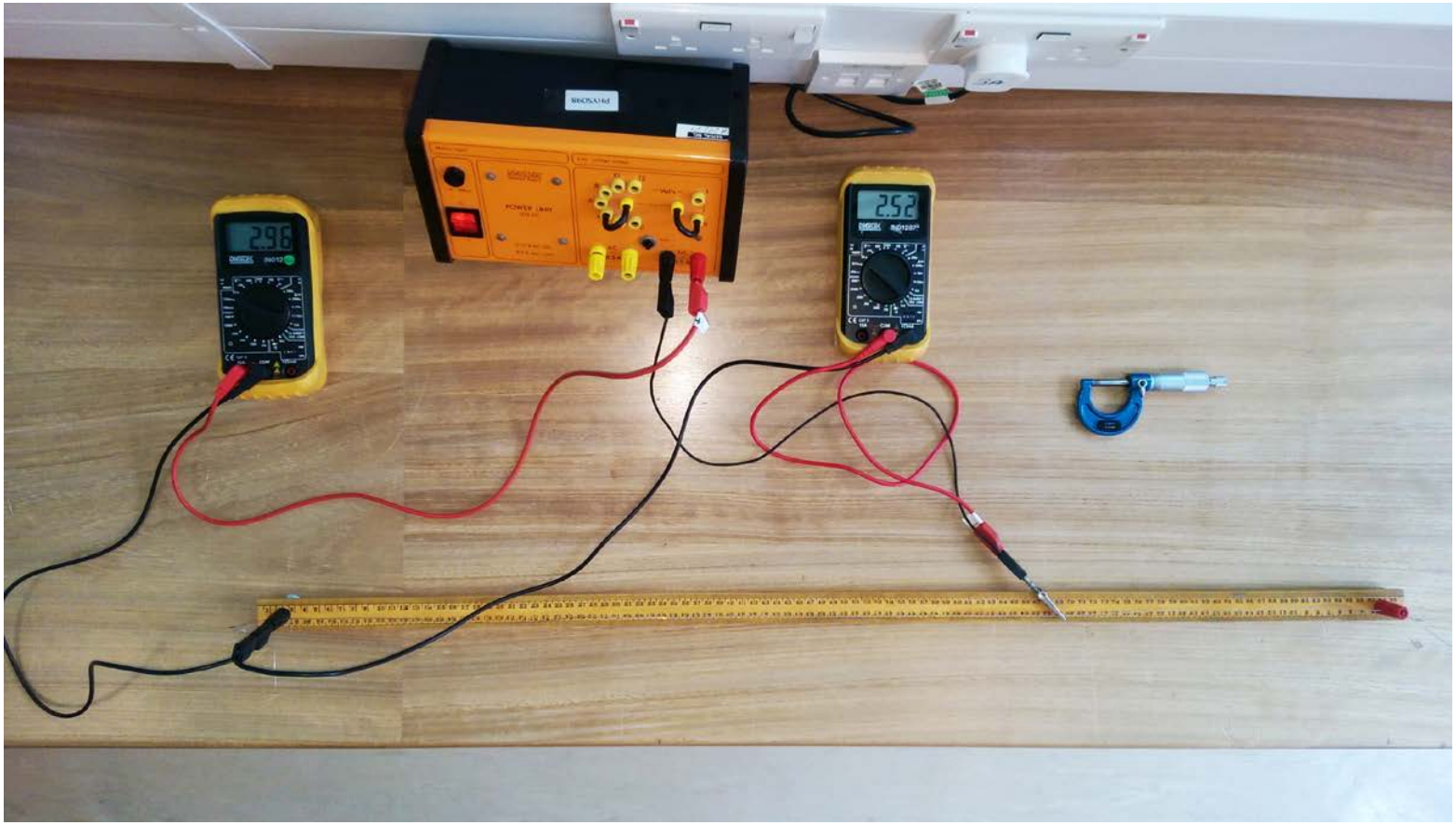

Copyright © AQA and its licensors. All rights reserved.

A view from above the circuit (with schematic symbols)

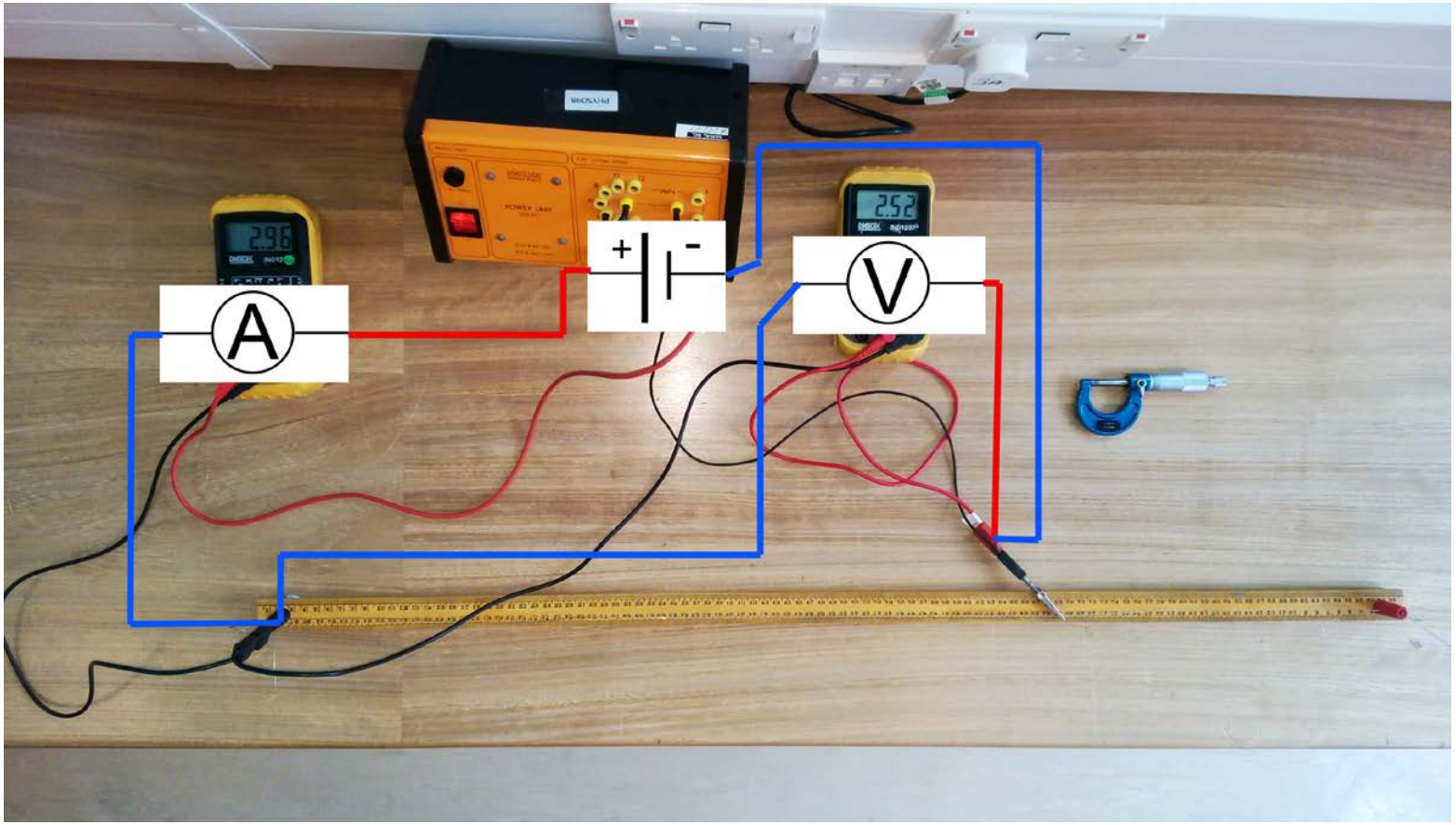

Copyright © AQA and its licensors. All rights reserved.