AQA

Please write clearly in block capitals.

Centre number | | | | | | Candidate number | | | | |

Surname _____

Forename(s) _____

Candidate signature _____
I declare this is my own work.

Level 3 Certificate/Extended Certificate
APPLIED SCIENCE

Unit 3 Science in the Modern World

Friday 24 January 2020 Afternoon Time allowed: 1 hour 30 minutes

Materials
For this paper you must have:
- a clean copy of pre-release **Sources A**, **B**, **C** and **D**
- a calculator.

Instructions
- Use black ink or black ball-point pen.
- Fill in the boxes at the top of this page.
- Answer **all** questions.
- You must answer the questions in the spaces provided. Do **not** write outside the box around each page or on blank pages.
- If you need extra space for your answer(s), use the lined pages at the end of this book. Write the question number against your answer(s).
- Do all rough work in this book. Cross through any work you do not want to be marked.

Information
- You will be provided with copies of pre-release **Sources A**, **B**, **C** and **D**.
- There are two sections in this paper – **Section A** and **Section B**.
- You should answer all questions in each section.
- You should spend approximately 1 hour on **Section A** and 30 minutes on **Section B**.
- The marks for questions are shown in brackets.
- The maximum mark for this paper is 60.

Advice
Read each question carefully.

For Examiner's Use	
Question	Mark
1	
2	
3	
4	
5	
6	
7	
8	
9	
10	
11	
TOTAL	

Do not write outside the box

Section A

This section is based on **Sources A**, **B**, **C** and **D**.

Answer **all** questions in this section.

0 1 **Source A** describes how corals and algae live together in a relationship known as mutualistic symbiosis.

The coral receives a benefit from the relationship with the algae.

What is the benefit that the coral receives from the algae?

Tick (✓) **one** box.

[1 mark]

Oxygen ☐

Shelter ☐

Sugar ☐

Warmth ☐

1

Do not write outside the box

0 2 **Source A** states that coral bleaching damages the coral. The coral dies if the bleaching lasts for longer than a few weeks.

0 2 . 1 Explain the colour change that takes place during coral bleaching.

[3 marks]

_____

_____

_____

_____

_____

_____

0 2 . 2 Give **two** reasons why the coral dies if the bleaching lasts for longer than a few weeks.

[2 marks]

1 _____

_____

2 _____

_____

5

Turn over for the next question

Do not write outside the box

0 3 Explain the 'fundamental contradiction' referred to by the author of **Source A**.

[3 marks]

3

Do not write outside the box

0 4 **Source B** describes a possible ban on certain sunscreens in Hawaii.

0 4 . 1 Why does the government in Hawaii want to ban certain sunscreens?

[1 mark]

_____

_____

0 4 . 2 Suggest **two** reasons why people in Hawaii might want this ban more than people in other parts of the world.

[2 marks]

1 _____

_____

2 _____

_____

0 4 . 3 New sunscreens may be developed to replace the banned sunscreens.

What type of scientist will study the reactions of chemicals in order to make a new sunscreen?

Tick (✓) **one** box.

[1 mark]

Environmental scientist ☐

Laboratory technician ☐

Pharmacologist ☐

Research scientist ☐

4

Do not write outside the box

0 5 **Source B** refers to a 'lack of peer-reviewed evidence suggesting that sunscreen caused coral bleaching'.

0 5 . 1 Who is responsible for making amendments to scientific articles during the process of peer review?

Tick (✓) **one** box.

[1 mark]

Author ☐

Editor ☐

Journalist ☐

0 5 . 2 Why might 'a lack of peer-reviewed evidence' lead to some people not wanting a ban on sunscreens?

[1 mark]

_____

_____

0 5 . 3 Suggest **two** other reasons why there might be opposition to the ban.

[2 marks]

1 _____

_____

2 _____

_____

4

Do not write outside the box

0 6 The diagram in **Source C** shows a new machine designed to help reduce coral bleaching.

0 6 . 1 Suggest the purpose of the:

- pontoon
- solar panels
- electric motor.

[3 marks]

Pontoon _____

_____

Solar panels _____

_____

Electric motor _____

_____

0 6 . 2 A material scientist tests the materials used to make the pontoon.

Suggest **two** properties that the materials used to make the pontoon would need to be tested for.

[2 marks]

Property 1 _____

Property 2 _____

0 6 . 3 Give **one** role of a marine biologist in evaluating the success of this machine.

[1 mark]

_____

_____

6

Do not write outside the box

0 7 Coral bleaching could lead to the global extinction of coral ecosystems.

Source D describes how scientists in Florida are trying to prevent global extinction of coral ecosystems.

0 7 . 1 A rise in seawater temperature causes coral damage in Florida.

Give **two** other causes of coral damage in Florida.

[2 marks]

1 _____

_____

2 _____

_____

0 7 . 2 Describe how scientists in Florida are growing new coral.

[2 marks]

_____

_____

_____

_____

0 7 . 3 Give **one** advantage of growing coral in the way you described in Question **07.2** rather than allowing it to grow naturally.

[1 mark]

_____

_____

0 7 . 4 One role of the Coral Restoration Foundation is to grow new coral.

Give **one** other role of the Coral Restoration Foundation that may contribute to preventing global extinction of coral ecosystems.

[1 mark]

_____

_____

Do not write outside the box

0 7 . 5 Only some of the corals that were planted in 2018 survived.

Calculate the approximate number of corals planted in 2018 that survived at least 1 year.

[2 marks]

Number of corals = _____

8

Turn over for the next question

Do not write outside the box

0 8 You are an environmental scientist.

Your role involves visiting schools and colleges to provide information for students about:

- what coral bleaching is
- what causes coral bleaching
- how scientists are addressing the problem of coral bleaching.

You are searching for valid articles from the media to engage sixth form students with the topic of coral bleaching.

Describe the validity of each source, **A**, **B**, **C and D**, and its effectiveness at engaging and providing information to the students.

[9 marks]

Do not write outside the box

Extra space

9

Do not write outside the box

Section B

Answer **all** questions in this section.

0 9

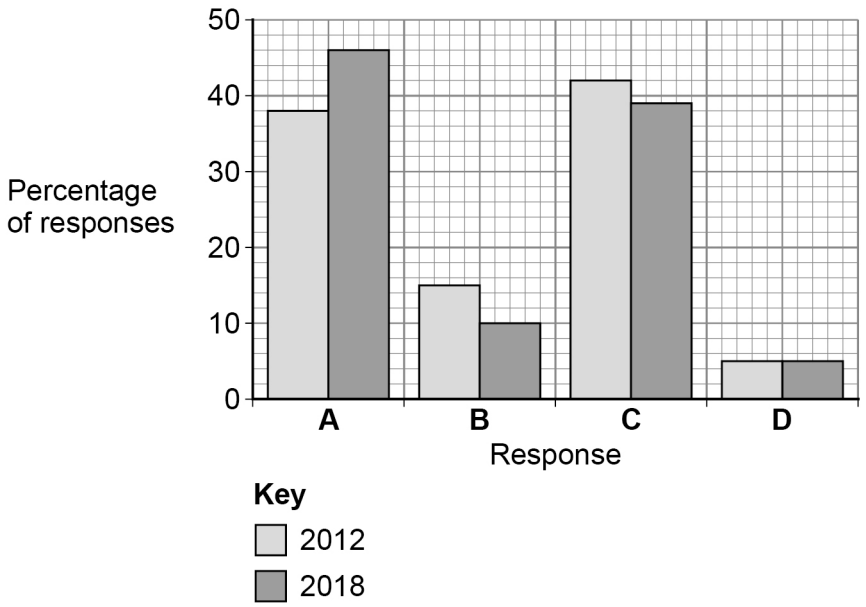

Figure 1

A survey conducted in the UK every year since 2012 asked members of the public for their opinion on climate change.

People were asked to select **one** of the following four responses about the causes of climate change:

Response A: Climate change is mainly due to human activities
Response B: Climate change is mainly due to natural processes
Response C: Climate change is due to a mixture of both human activities and natural processes
Response D: Don't know anything about climate change

Figure 1 shows the data collected from this survey in 2012 and 2018.

0 9 . 1 What does this survey show about the changes in attitudes towards climate change between 2012 and 2018?

[2 marks]

Do not write outside the box

0 9 . 2 Give **one** reason why a bar chart is used in **Figure 1** to show the results of the survey.

[1 mark]

_____

_____

0 9 . 3 Suggest **two** ways that the media may have contributed to a change in attitude to climate change.

[2 marks]

1 _____

_____

2 _____

_____

0 9 . 4 Suggest **two** pieces of additional information that would be needed in order to assess the validity of the data from the survey.

[2 marks]

1 _____

_____

2 _____

_____

7

Turn over for the next question

Do not write outside the box

1 0

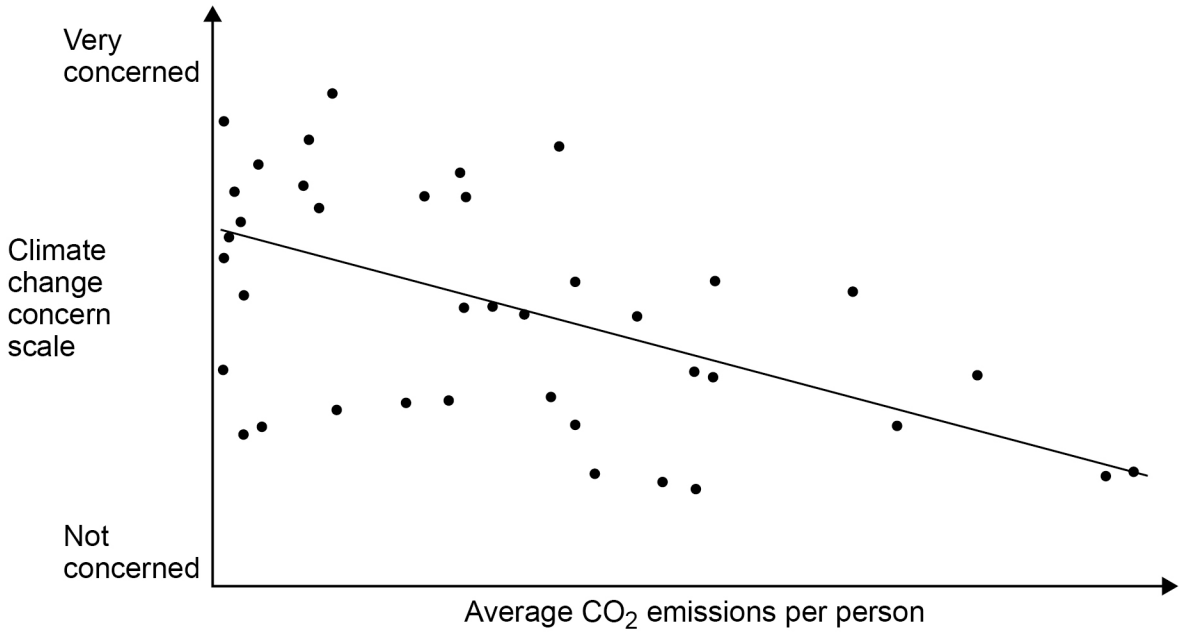

Figure 2

Environmental groups and governments around the world collect and analyse data about climate change.

Figure 2 shows a trend for global attitudes to climate change.

'Climate change concern scale' is a measure of a population's concern about climate change in each country.

Each point on the graph represents a country.

Explain why the trend shown in the graph is a global problem for the future.

[3 marks]

3

Do not write outside the box

1 1 There is evidence that greenhouse gases contribute to climate change.

Carbon dioxide is a greenhouse gas.

Table 1 shows data for greenhouse gas emissions in the UK in 1990 and 2016.

Table 1

Sector	Greenhouse gas emissions / million tonnes	
	1990	**2016**
Energy supply	277.9	120.2
Business	114.7	81.5
Transport	128.1	125.8
Public	13.5	8.2
Industrial processes	59.9	10.5
Land use and forestry	–2.1	–14.6
Waste management	66.7	19.9
Total	658.7	351.5

1 1 . 1 Calculate the percentage decrease in total greenhouse gas emissions between 1990 and 2016.

[2 marks]

Percentage decrease = _____ %

Question 11 continues on the next page

Do not write outside the box

Greenhouse gas emissions from the energy supply sector have decreased by more than 50% between 1990 and 2016.

1 1 . 2 Explain why there has been a decrease in greenhouse gas emissions from the energy supply sector.

[2 marks]

_____

_____

_____

_____

1 1 . 3 Which **two** sectors had greater percentage decreases than the energy supply sector between 1990 and 2016?

Do **not** include land use and forestry in your answer.

[2 marks]

1 _____

2 _____

Do not write outside the box

Greenhouse gas emissions from the land use and forestry sector are recorded as negative numbers.

1 1 . 4 Explain why emissions from the land use and forestry sector are recorded as negative numbers.

[2 marks]

_____

_____

_____

_____

1 1 . 5 Suggest **two** reasons why the greenhouse gas emissions for the land use and forestry sector have become more negative between 1990 and 2016.

[2 marks]

1 _____

_____

2 _____

_____

10

END OF QUESTIONS

Do not write outside the box

There are no questions printed on this page

DO NOT WRITE ON THIS PAGE
ANSWER IN THE SPACES PROVIDED

Do not write outside the box

Question number	**Additional page, if required.** **Write the question numbers in the left-hand margin.**

Do not write outside the box

Question number	**Additional page, if required.** **Write the question numbers in the left-hand margin.**

Copyright information

For confidentiality purposes, all acknowledgements of third-party copyright material are published in a separate booklet. This booklet is published after each live examination series and is available for free download from www.aqa.org.uk.

Permission to reproduce all copyright material has been applied for. In some cases, efforts to contact copyright-holders may have been unsuccessful and AQA will be happy to rectify any omissions of acknowledgements. If you have any queries please contact the Copyright Team.

Copyright © 2020 AQA and its licensors. All rights reserved