A

AQA

Surname _____

Other Names _____

Centre Number _____

Candidate Number _____

Candidate Signature _____

I declare this is my own work.

AS
PSYCHOLOGY

Paper 1 Introductory topics in psychology

7181/1

Monday 11 May 2020 Afternoon

Time allowed: 1 hour 30 minutes

At the top of the page, write your surname and other names, your centre number, your candidate number and add your signature

[Turn over]

J U N 2 0 7 1 8 1 1 0 1

BLANK PAGE

For this paper you may use:
- **a calculator.**

INSTRUCTIONS

- **Use black ink or black ball-point pen.**
- **Answer ALL questions.**
- **You must answer the questions in the spaces provided. Do NOT write on blank pages.**
- **If you need extra space for your answer(s), use the lined pages at the end of this book. Write the question number against your answer(s).**
- **Do all rough work in this book. Cross through any work you do not want to be marked.**

INFORMATION

- **The marks for questions are shown in brackets.**
- **The maximum mark for this paper is 72.**
- **You will be assessed on your ability to:**
  – use good English
  – organise information clearly
  – use specialist vocabulary where appropriate.

DO NOT TURN OVER UNTIL TOLD TO DO SO

SECTION A

SOCIAL INFLUENCE

Answer ALL questions in this section.

0 1 **Outline and explain the findings of Milgram's investigation into the effect of location on obedience. [4 marks]**

[Turn over]

0 2 **Apart from ethical issues, briefly evaluate the methodology of Milgram's research into obedience. [4 marks]**

[Turn over]

0 3 **A teacher wanted to investigate the attitudes of students in her school to the school's homework policy. She used a volunteer sample of students from the school. All the students who volunteered were over 16 years of age. The students were interviewed in groups of four.**

0 3 . 1 **Write a brief consent form that would have been suitable to obtain informed consent from the participants in this study.**

The consent form should:

- **include some detail of what participants might expect to happen**
- **refer to ethical issues.**

[4 marks]

0 3 . 2 **Explain how using stratified sampling might improve the design of this study. [2 marks]**

0 3 . 3 **One of the participants, Ava, strongly believed that the amount of homework she was set was fair. However, when the teacher interviewed her with her three friends, the friends said they thought they had too much homework. Ava also said she thought there was too much homework.**

Use your knowledge of conformity to explain ONE reason for Ava's behaviour. [2 marks]

_____

_____

_____

_____

_____

_____

[Turn over]

0 4 **Outline and evaluate locus of control as an explanation for resistance to social influence. [8 marks]**

[Turn over]

[Turn over]

24

BLANK PAGE

[Turn over]

SECTION B

MEMORY

Answer ALL questions in this section.

0 5 A researcher investigated coding in short-term memory using the same participants in both conditions.

- In the first condition, he read out a list of 10 different sounding words.
- In the second condition, he read out a list of 10 similar sounding words.

The researcher recorded how many words participants recalled correctly in each condition.

TABLE 1 below shows the results of his study.

TABLE 1

Mean number of words recalled and standard deviations

	Different sounding words	Similar sounding words
Mean	7.1	4.6
Standard deviation	1.9	0.6

0 5 . 1 **What do the mean values in TABLE 1 suggest about coding in short-term memory? Justify your answer. [2 marks]**

0 5 . 2 **What do the standard deviation values in TABLE 1 suggest? Justify your answer. [2 marks]**

[Turn over]

0 5 . 3 **Explain how using counterbalancing might improve the design of the study. [2 marks]**

0 6 **Sherry can remember her tenth birthday party when she was on holiday in France. During this holiday her father taught her how to swim. Although it took time for her to learn, she barely has to think about how to swim now. Sherry can also remember the French words for the food she ate while they were in France, even though she did not speak any French before the holiday.**

With reference to Sherry's experiences, explain THREE different types of long-term memory. [6 marks]

0 7 **Outline retroactive interference as an explanation for forgetting. [3 marks]**

[Turn over]

0 8 **Briefly explain ONE strength of interference theory as an explanation for forgetting.**
[2 marks]

0 9 **Describe the working memory model. [4 marks]**

1 0 **Explain ONE limitation of the working memory model. [3 marks]**

24

BLANK PAGE

[Turn over]

SECTION C

ATTACHMENT

Answer ALL questions in this section.

Only ONE answer per question is allowed.

For each question completely fill in the circle alongside the appropriate answer.

CORRECT METHOD

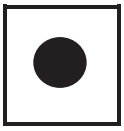

WRONG METHODS

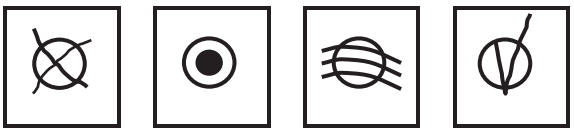

If you want to change your answer you must cross out your original answer as shown.

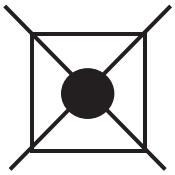

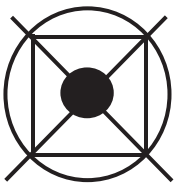

If you wish to return to an answer previously crossed out, ring the answer you now wish to select as shown.

1 1 **In van Ijzendoorn's research on cross-cultural variations in attachment, which one of the following countries had the highest number of insecure-resistant children?**

Shade ONE box only. [1 mark]

- ○ **A China**
- ○ **B Germany**
- ○ **C Israel**
- ○ **D Sweden**

[Turn over]

1 2 **Describe how Lorenz studied attachment in animals. [5 marks]**

[Turn over]

Aleksei is five months old, Myra is seven months old and Karen is two years old. They all attend day care while their parents work.

Aleksei is happy when playing with the childminder, but he is not upset when his mother leaves, nor is he upset when he meets strangers.

Myra gets upset when her mother leaves her. She does not like meeting strangers and does not reach out to be picked up by the childminder when she arrives at day care.

Karen gets upset when her mother leaves her and also gets upset when the childminder leaves her.

1 3 **Schaffer identified stages of attachment. Which of Schaffer's stages best matches the behaviour shown by EACH child? In EACH case, explain your answer. [6 marks]**

[Turn over]

1 4 **Discuss research into the influence of early attachment on adult relationships. [12 marks]**

You may use this space to plan your answer.

[Turn over]

[Turn over]

[Turn over]

END OF QUESTIONS

24

Additional page, if required.
Write the question numbers in the left-hand margin.

Additional page, if required.

Write the question numbers in the left-hand margin.

BLANK PAGE

For Examiner's Use	
Section	Mark
A	
B	
C	
TOTAL	

Copyright information

For confidentiality purposes, all acknowledgements of third-party copyright material are published in a separate booklet. This booklet is published after each live examination series and is available for free download from www.aqa.org.uk.

Permission to reproduce all copyright material has been applied for. In some cases, efforts to contact copyright-holders may have been unsuccessful and AQA will be happy to rectify any omissions of acknowledgements. If you have any queries please contact the Copyright Team.

Copyright © 2020 AQA and its licensors. All rights reserved.