A

AQA

Surname _____

Other Names _____

Centre Number _____

Candidate Number _____

Candidate Signature _____

I declare this is my own work.

A-level
COMPUTER SCIENCE
Paper 2
7517/2

Tuesday 9 June 2020 Morning

Time allowed: 2 hours 30 minutes

At the top of the page, write your surname and other names, your centre number, your candidate number and add your signature.

[Turn over]

JUN2075172 01

BLANK PAGE

For this paper you must have:
- **a calculator.**
- **an insert**

INSTRUCTIONS

- **Use black ink or black ball-point pen.**
- **Answer ALL questions.**
- **You must answer the questions in the spaces provided. Do not write on blank pages.**
- **If you need extra space for your answer(s), use the lined pages at the end of this book. Write the question number against your answer(s).**
- **Do all rough work in this book. Cross through any work you do not want to be marked.**

[Turn over]

INFORMATION

- **The marks for questions are shown in brackets.**
- **The maximum mark for this paper is 100.**

ADVICE

- In some questions you are required to indicate your answer by completely shading a lozenge alongside the appropriate answer as shown.

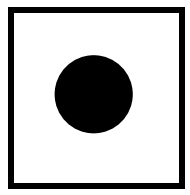

- If you want to change your answer you must cross out your original answer as shown.

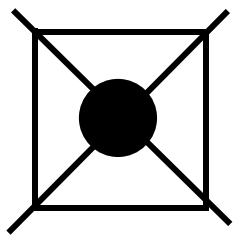

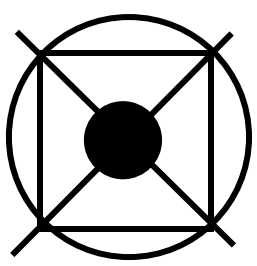

- If you wish to return to an answer previously crossed out, ring the answer you now wish to select as shown.

DO NOT TURN OVER UNTIL TOLD TO DO SO

Answer ALL questions.

0 1 . 1

A sound has been sampled and recorded. The sound was sampled for 1 minute and 40 seconds at a sample rate of 8000 Hz with a 16-bit sample resolution.

A sample rate of 1 Hz means that one sample has been taken every second.

Calculate the minimum amount of storage space, IN BYTES, needed to store the sampled sound.

You should show your working.
[2 marks]

Answer _____

[Turn over]

0 1 . 2

An analogue to digital converter (ADC) was used during the sampling process.

Explain the principles of operation of an ADC. [2 marks]

4

BLANK PAGE

[Turn over]

0 2

Questions 02.2, 02.3, 02.4 and 02.5 use a normalised floating point representation with a 7-bit mantissa and a 5-bit exponent, both stored using two's complement.

0 2 . 1

Non-integer values such as -1.65 and 23/1068 can be represented by a computer using a fixed point or a floating point system.

State ONE advantage of using a floating point system over a fixed point system and ONE advantage of using a fixed point system over a floating point system.

You should assume that the two systems use the same number of bits to store a value. [2 marks]

Advantage of floating point

Advantage of fixed point

[Turn over]

0 2 . 2

The following is a floating point representation of a number:

1 ●	0	1	0	1	0	0

MANTISSA

1	1	1	0	1

EXPONENT

Calculate the decimal equivalent of the number.

Express your answer to at least four decimal places or as a fraction. You should show your working. [2 marks]

Answer _____

[Turn over]

Questions 02.2, 02.3, 02.4 and 02.5 use a normalised floating point representation with a 7-bit mantissa and a 5-bit exponent, both stored using two's complement.

0 2 . 3

Write the normalised floating point representation of the decimal value 1632 in the boxes below.

You should show your working.
[3 marks]

Answer

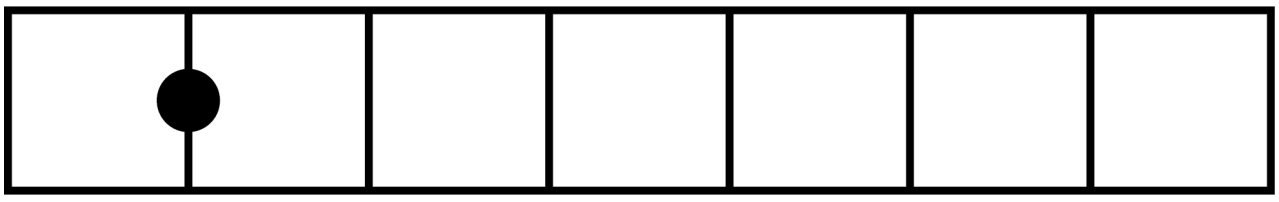

MANTISSA

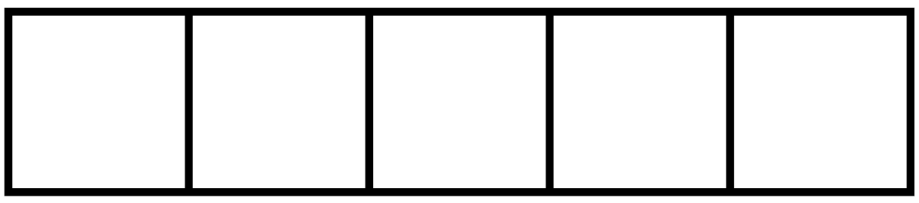

EXPONENT

[Turn over]

Questions 02.2, 02.3, 02.4 and 02.5 use a normalised floating point representation with a 7-bit mantissa and a 5-bit exponent, both stored using two's complement.

0 2 . 4

State, in DECIMAL, the highest (most positive) and lowest (most negative) values that could be represented by this floating point system.

You should show your working.
[3 marks]

Highest value _____

Lowest value _____

[Turn over]

0	2	.	5

When the decimal value 28.25 is converted into binary using this floating point system, a rounding error occurs.

Explain:

- **why a rounding error has occurred, AND**
- **what the system might do when the value 28.25 is converted into binary.**

[2 marks]

[Turn over]

12

0 3 . 1

FIGURE 1, in the separate insert, shows how some of the components inside a computer are connected together. The computer uses the von Neumann architecture. Some of the names of components have been omitted from FIGURE 1 and replaced with the numbers ❶ to ❺

Complete TABLE 1, on the opposite page, by writing in the COMPONENT NUMBER column the numbers from FIGURE 1 that correspond to the COMPONENT NAMES. [2 marks]

TABLE 1

Component Name	Component Number (1–5)
Address Bus	
Data Bus	
Main Memory	
Processor	
USB I/O Controller	

[Turn over]

0 3 . 2

The computer has 4 gibibytes of memory installed. How many kibibytes is this equivalent to? [1 mark]

Answer _____

0 3 . 3

A tablet computer uses the Harvard architecture. Describe TWO advantages of using the Harvard architecture compared to the von Neumann architecture. [2 marks]

Advantage 1 _____

_____

_____

_____

Advantage 2 _____

_____

_____

_____

0 3 . 4

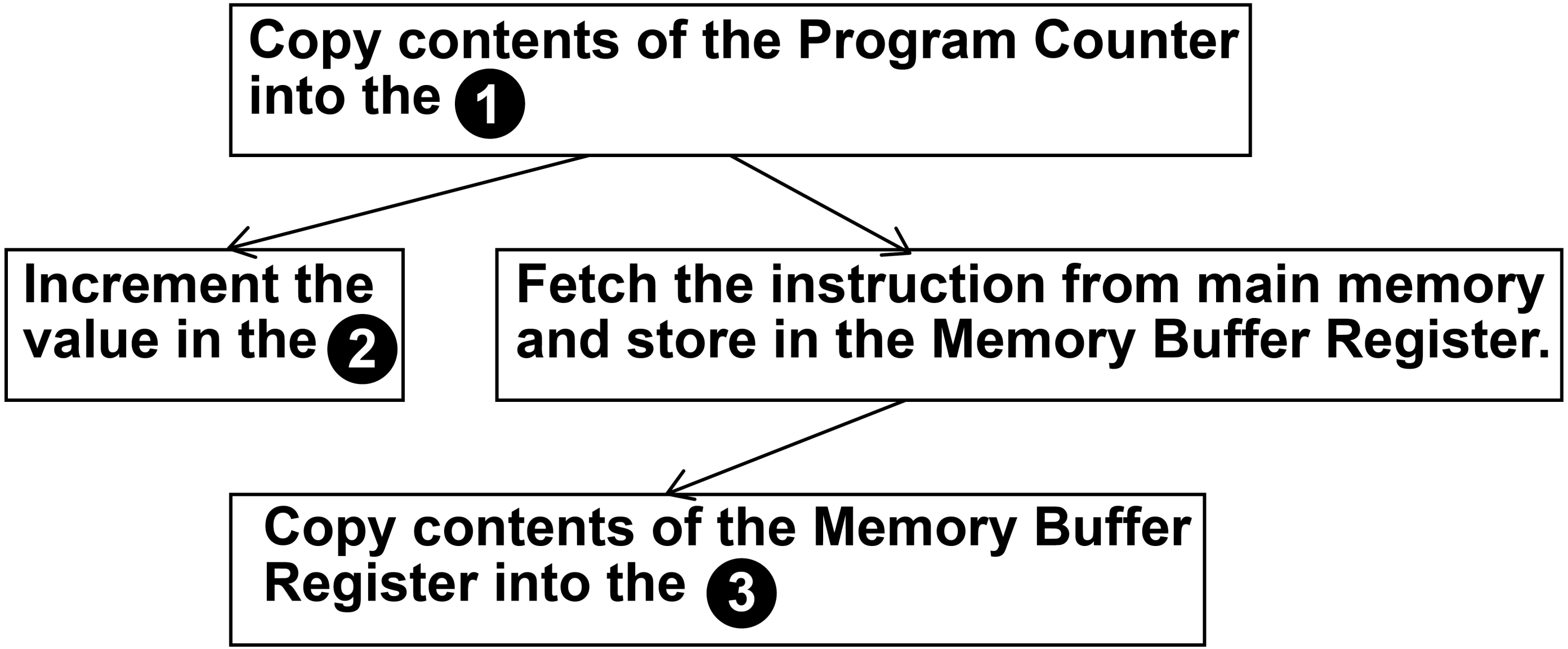

FIGURE 2

The diagram in FIGURE 2, on the opposite page, describes the fetch part of the Fetch-Executecycle. Some of the names of registers have been omitted from the figure and replaced with the numbers ❶ to ❸

State the FULL NAMES of the registers that should appear in the diagram where the numbers are. [2 marks]

Number	Full Name of Register
❶	
❷	
❸	

[Turn over]

0 3 . 5

Interrupts can be generated by devices connected to the processor during the Fetch-Execute cycle.

Describe the role of interrupts.
[2 marks]

0 3 . 6

Explain why the volatile environment (the contents of registers) must be saved before an interrupt is serviced. [2 marks]

0 3 . 7

Explain the relationship between hardware and software. [1 mark]

_____

_____

_____

_____

12

BLANK PAGE

[Turn over]

0 4

An estate agency makes details of the properties that it has for sale available to potential customers through a website. The details of the properties and other data that are useful to the agency are stored in a relational database.

The individual web pages about specific properties that a customer can view are generated dynamically by a program from the data in the database.

A client-server system, which uses CRUD and REST, is used to provide details of properties in a web page that is being viewed in a web browser on a client computer.

FIGURE 3, in the separate insert, shows the structure of the relations in the database.

0 4 . 1

The list below contains four statements about the principles of CRUD and REST. One of these statements is false.

Shade ONE lozenge to indicate which statement is FALSE. [1 mark]

○ **A CRUD is an acronym for Create, Retrieve, Update, Delete.**

○ **B REST allows JavaScript to communicate with the server using the HTTP protocol.**

○ **C The database is connected to the web browser using REST.**

○ **D The REST API will be created and run on the client computer.**

[Turn over]

An SQL query is executed to retrieve some details about properties with at least four bedrooms in a particular area. The following two records are found:

Property ID	House Num	Street	Bedrooms
8026	12	Chester Drive	4
9034	23a	Castle Street	5

These records could be sent from the server to the client using XML or JSON.

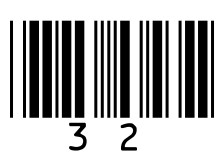

FIGURE 4, in the separate insert, shows the query results encoded using each of these methods.

0 4 . 2

Shade ONE lozenge to identify the method of encoding used by REPRESENTATION 2. [1 mark]

○ **A JSON**

○ **B XML**

[Turn over]

0 4 . 3

State TWO reasons why it could be argued that JSON is better than XML. [2 marks]

Reason 1 _____

_____

_____

_____

Reason 2 _____

_____

_____

_____

0 4 . 4

A composite primary key has been selected for the Viewing relation. This consists of the attributes BuyerID, PropertyID and ViewingDate.

In selecting these attributes to form the primary key, what assumption has the database designer made about the behaviour of the buyers? [1 mark]

[Turn over]

0 4 . 5

Write an SQL query that will retrieve from the database the list of all properties that the buyer with BuyerID 23 might be interested in buying. The properties should:

- **be in the buyer's desired area**
- **have at least the minimum number of bedrooms the buyer requires**
- **cost no more than the maximum price that the buyer is prepared to pay.**

The list of properties returned should only include, for each property, the following details:

- **the PropertyID**
- **the street that the property is on**
- **the number of bedrooms that the property has**
- **the asking price for the property.**

The list should be ordered with the most expensive property at the top of the list and the least expensive at the bottom of the list. [5 marks]

[Turn over]

10

0	5

FIGURE 5, in the separate insert, shows a computer (COMPUTER A) which is located on a LAN in the UK. It is connected, via the Internet, to an email server (COMPUTER B) which is located on a LAN in Belgium.

COMPUTER A has IP address 192.168.2.3 and COMPUTER B has the public IP address 141.134.27.8

0 5 . 1

The computers on subnet 192.168.2.0 have been configured using the DHCP system.

State ONE advantage of using the DHCP system. [1 mark]

_____

_____

_____

_____

[Turn over]

0 5 . 2

COMPUTER A has the IP address 192.168.2.3

Many other computers connected to the Internet have the same IP address.

Explain how two or more computers connected to the Internet can have the same IP address and still communicate with each other. [2 marks]

BLANK PAGE

[Turn over]

0 5 . 3

In addition to routing, ROUTER A3 also acts as a firewall to protect the computers on the LAN in the UK.

Explain FOUR different ways that a firewall can protect computers on a LAN. [4 marks]

[Turn over]

0 5 . 4

A packet of data is to be transmitted across the Internet from COMPUTER A in the UK to COMPUTER B in Belgium. A checksum will be used to attempt to detect if any errors have occurred during the transmission.

Explain how:

- **COMPUTER A will use a subnet mask to determine whether or not it can send the packet directly to COMPUTER B across the LAN or if the packet must be sent via the Internet**
- **the packet will be routed across the Internet**
- **the checksum can be used to determine if the received packet has been changed during the transmission.**

In your answer you will be assessed on your ability to follow a line of reasoning to produce a coherent, relevant and structured response. [12 marks]

[Turn over]

0 6 . 1

FIGURE 6 shows truth tables for four logic gates. The truth tables are labelled TABLE A, TABLE B, TABLE C and TABLE D.

FIGURE 6

TABLE A		
Inputs		Output
0	0	1
0	1	0
1	0	0
1	1	0

TABLE B		
Inputs		Output
0	0	0
0	1	1
1	0	1
1	1	0

TABLE C		
Inputs		Output
0	0	1
0	1	0
1	0	0
1	1	1

TABLE D		
Inputs		Output
0	0	0
0	1	1
1	0	1
1	1	1

Shade in ONE lozenge to indicate which truth table DOES NOT represent one of the logic gates: OR, XOR, NOR.
[1 mark]

○ **TABLE A**

○ **TABLE B**

○ **TABLE C**

○ **TABLE D**

[Turn over]

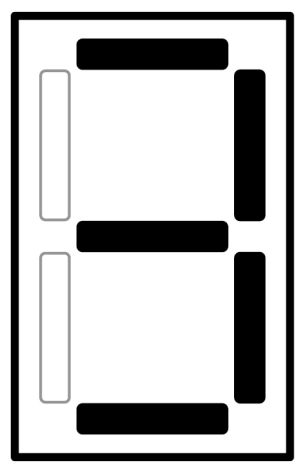

A 7-segment display is a component used to display a digit on devices such as calculators. A 7-segment display consists of seven lights (called segments) which can be illuminated individually to make the shapes of digits. For example, the digit 3 could be displayed by illuminating five of the seven segments like this (black shading indicates an illuminated segment):

FIGURE 7, in the separate insert, shows part of a logic circuit which is designed to take a binary representation of a single decimal digit as its input and light up the segments to display the decimal digit. The part of the circuit shown controls the lighting of JUST ONE SEGMENT of the display.

BLANK PAGE

[Turn over]

0 6 . 2

Complete every empty cell in the truth table, on the opposite page, for the circuit in FIGURE 7.

- **The listed inputs to the table (X3, X2, X1, X0) represent the decimal digits 0–9 in binary, which are the only allowed inputs.**
- **The letters A–E have been used to label intermediate points on the circuit in FIGURE 7 to help you to work out the final output Q.**
- **Some of the cells have been completed for you.**

[4 marks]

INPUTS				INTERMEDIATE POINTS					OUTPUT
X3	X2	X1	X0	A	B	C	D	E	Q
0	0	0	0						
0	0	0	1	1	0	1	0	0	0
0	0	1	0						
0	0	1	1	1	1	0	0	1	1
0	1	0	0						
0	1	0	1	0	0	1	1	1	1
0	1	1	0	0	0	1	1	1	1
0	1	1	1						
1	0	0	0	1	0	1	0	0	1
1	0	0	1						

[Turn over]

FIGURE 8 shows the patterns of segments that are illuminated for each of the decimal digits 0–9.

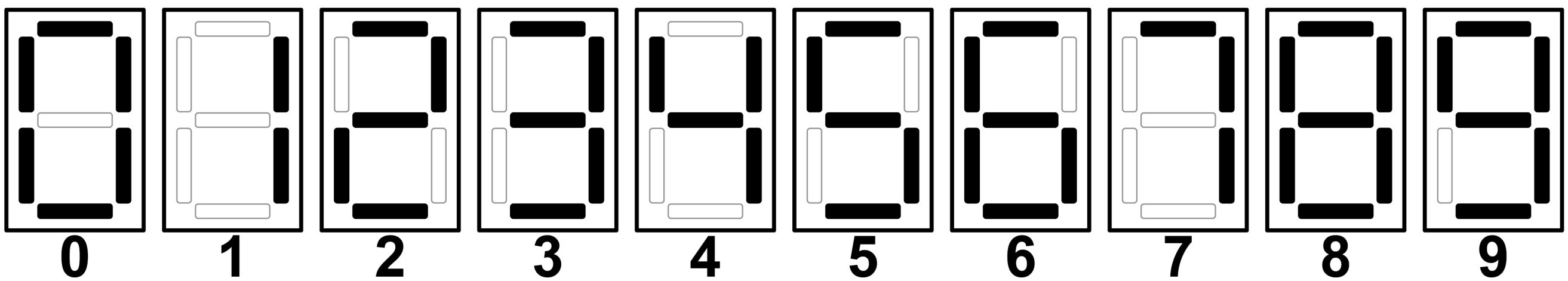

FIGURE 8

0 6 . 3

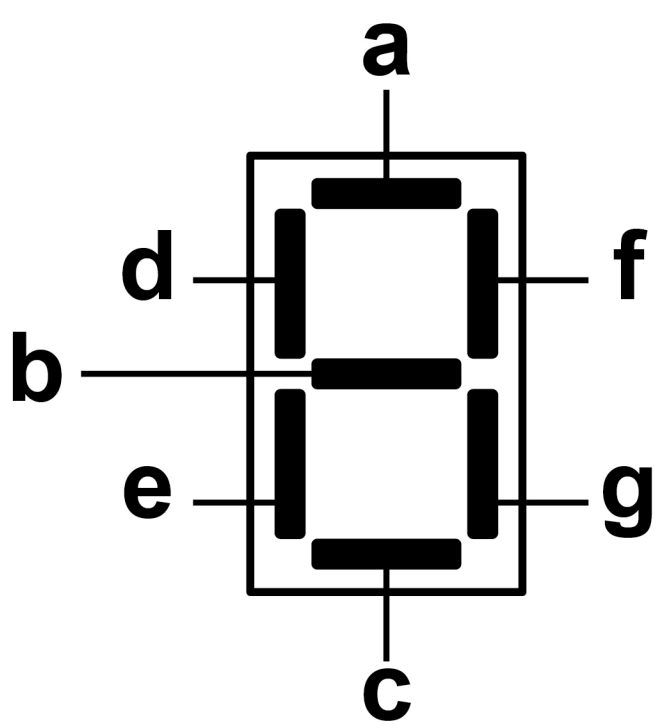

By considering the inputs and outputs of the circuit in FIGURE 7 and consulting your trace table, state which of the segments in the display (labelled a to g below) the output Q from the circuit is controlling. [1 mark]

Output Q is controlling segment _____

[Turn over]

0 6 . 4

Using the rules of Boolean algebra, simplify the following Boolean expression.

$$\overline{\overline{A \cdot (A + 1)} \cdot \overline{B}} \cdot \overline{\overline{A} + \overline{B + 0}}$$

You MUST show your working.
[4 marks]

Answer _____

[Turn over]

10

0 7 . 1

One of the numbers listed below is a member of the set of integers, the set of rational numbers and the set of real numbers, but IS NOT a member of either the set of irrational numbers or the set of natural numbers.

Shade ONE lozenge to indicate which number this is. [1 mark]

○ **A** -43

○ **B** $\frac{12}{35}$

○ **C** 87

○ **D** 107.834

0 7 . 2

Shade ONE lozenge to indicate which type of number would be most appropriate to use to measure the length of an item, such as a piece of rope. [1 mark]

○ **A Integer**

○ **B Irrational**

○ **C Natural**

○ **D Rational**

○ **E Real**

[Turn over]

2

0 8

A warehouse stores products that are waiting to be delivered to supermarkets. The products are packed onto pallets. For example, a pallet might hold 120 boxes of washing powder. All of the products on one pallet are of the same type.

The individual products on the pallets could be identified by labelling them individually with barcodes or by attaching RFID (radio-frequency identification) tags to them.

Each barcode/RFID tag would store a representation of a ProductID number that uniquely identifies the type of product (eg 102546 might represent a specific brand and box size of washing powder) together with an ItemID number that is unique to the specific item (eg box number 1 of the washing powder,

box number 2 of the washing powder etc).

FIGURE 9, in the separate insert, shows an example of five boxes of washing powder loaded onto a pallet and their ProductID and ItemID values.

FIGURE 10, in the separate insert, shows an excerpt from the simple database table that stores the details of the products that the warehouse has in stock.

Some pallets delivered to the warehouse will be of products that already exist in the database table. Other deliveries will be of pallets of items that don’t exist in the table because the warehouse has not stocked them before.

[Turn over]

BLANK PAGE

0 8 . 1

Explain why the warehouse owners might prefer the individual products to be identified using RFID tags. [2 marks]

0 8 . 2

Explain why the product manufacturers or supermarket owners might prefer the individual products to be identified using barcode labels. [2 marks]

0 8 . 3

Describe how an RFID reader would read the ProductID and ItemID values from RFID tags as pallets are delivered and explain how this data could be used to update the database table that stores details of the products that the warehouse has in stock.

You should include in your description references to the type(s) of SQL statements (eg INSERT, SELECT, UPDATE) that could be used and their purpose, but you do NOT need to write any SQL code. [6 marks]

[Turn over]

10

FIGURE 11 shows the format of a machine code instruction for a particular processor and one instruction in that format.

FIGURE 11

Opcode						Operand									
Basic Machine Operation					Addressing Mode										
1	0	0	1	1	1	1	0	0	1	1	1	1	0	1	0

0 9 . 1

If the operand can be used to refer to any location in the memory, how many memory locations can the processor address? [1 mark]

BLANK PAGE

0 9 . 2

One of the two addressing modes that the processor supports is immediate addressing.

Explain what is meant by immediate addressing. [1 mark]

[Turn over]

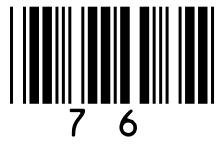

LABELS: A label is placed in the code by writing an identifier followed by a colon (:). To refer to a label the identifier of the label is placed after the branch instruction.

Interpretation of `<operand2>`

`<operand2>` **can be interpreted in two different ways, depending on whether the first character is a # or an R:**

- `#` **– use the decimal value specified after the** `#`**, eg** `#25` **means use the decimal value 25**
- `Rm` **– use the value stored in register** `m`**, eg** `R6` **means use the value stored in register 6**

The available general-purpose registers that the programmer can use are numbered 0–12.

BLANK PAGE

[Turn over]

0 9 . 3

The Vernam cipher encrypts a plaintext character by performing a logical operation between a character in the plaintext and part of the key.

Write an assembly language program, using the AQA assembly language instruction set in TABLE 2, in the separate insert, to encrypt a plaintext character using this method.

You should assume that:

- **the character code of the plaintext character to be encrypted is stored in memory location 101**
- **the part of the key to use to encrypt the character is stored in memory location 102**

The encrypted ciphertext character should be stored in memory location 103. [3 marks]

[Turn over]

0 9 . 4

A message has been encrypted using the Caesar cipher with a key value of 5.

Using the Caesar cipher, each capital letter is replaced by another capital letter (as determined by the key value) whenever it is encrypted or decrypted.

The pseudocode in FIGURE 12, on the opposite page is supposed to decrypt a single capital letter character in the message, but it does not work properly.

FIGURE 12

```
asciicode ← CHAR_TO_INT(ciphertextcharacter)
asciicode ← asciicode - 5
plaintextcharacter ← INT_TO_CHAR(asciicode)
```

- `CHAR_TO_INT` **is a function that returns the ASCII code of a character.**
- `INT_TO_CHAR` **is a function that returns the character corresponding to an ASCII code.**

[Turn over]

The ASCII code for capital letters is shown in FIGURE 13.

FIGURE 13

Letter	ASCII Code
A	65
B	66
C	67
D	68
E	69
F	70
G	71
H	72
I	73
J	74
K	75
L	76
M	77

Letter	ASCII Code
N	78
O	79
P	80
Q	81
R	82
S	83
T	84
U	85
V	86
W	87
X	88
Y	89
Z	90

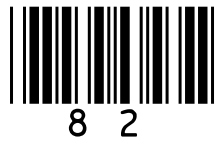

By analysing the pseudocode in FIGURE 12, on page 81, explain what the problem with the algorithm represented by the pseudocode is AND how it could be rectified. [3 marks]

8

1	0

A company provides a social media service through which members can share information about themselves and view information and news from their friends.

The service also displays current affairs news stories to its members. The service does not have journalists who write the stories but instead it uses algorithms to select news stories written by other organisations and individuals and shows these. Different news stories may be shown to different members.

Discuss:

- **how algorithms might determine which current affairs news stories to display to an individual member**

- **the moral, ethical and legal considerations that the developers of the system and its operators should consider in relation to how the algorithms work and which news stories are displayed.**

[6 marks]

[Turn over]

6

11.1

The list `towers` **is defined as:**

```
towers = ["Blackpool", "Paris",
"New Brighton", "Toronto"]
```

What are the head and tail of this list? [1 mark]

Head _____

_____

Tail _____

_____

[Turn over]

11.2

FIGURE 14 shows some code written in a functional programming language.

FIGURE 14

```
total [] = 0
total (x:xs) = x + total (xs)
```

The following notes are provided to help you understand the syntax of the code in FIGURE 14:

- `[]` **is the empty list**
- `(x:xs)` **as the argument to a function splits a list into two parts, the head** `x` **and tail** `xs`**.**

Describe how the `total` **function works to add up all of the numbers in a list. [3 marks]**

[Turn over]

Functional programming languages support higher-order functions such as `map` and `fold`.

11.3

Explain what a higher-order function is. [2 marks]

11.4

What is the result of this application of the `fold` function?

```
fold (*) 1 [2, 3, 2]
```

[1 mark]

Result _____

_____

END OF QUESTIONS

/7

Additional page, if required.
Write the question numbers in the left-hand margin.

Additional page, if required.
Write the question numbers in the left-hand margin.

Additional page, if required.
Write the question numbers in the left-hand margin.

Additional page, if required.
Write the question numbers in the left-hand margin.

BLANK PAGE

For Examiner's Use	
Question	Mark
1	
2	
3	
4	
5	
6	
7	
8	
9	
10	
11	
TOTAL	

Copyright information

For confidentiality purposes, all acknowledgements of third-party copyright material are published in a separate booklet. This booklet is published after each live examination series and is available for free download from www.aqa.org.uk.

Permission to reproduce all copyright material has been applied for. In some cases, efforts to contact copyright-holders may have been unsuccessful and AQA will be happy to rectify any omissions of acknowledgements. If you have any queries please contact the Copyright Team.

Copyright © 2020 AQA and its licensors. All rights reserved.