A

AQA

Surname _____

Other Names _____

Centre Number _____

Candidate Number _____

Candidate Signature _____

I declare this is my own work.

# Functional Skills Level 2

# MATHEMATICS

## Paper 1 Non-Calculator

## 8362/1

Time allowed: 30 minutes

At the top of the page, write your surname and other names, your centre number, your candidate number and add your signature.

[Turn over]

N 0 V 2 1 8 3 6 2 1 0 1

**For this paper you must have:**
- **mathematical instruments.**

**You must NOT use a calculator.**

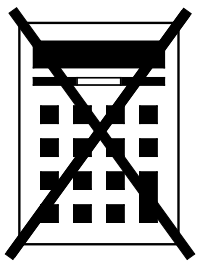

## INSTRUCTIONS

- **Use black ink or black ball-point pen. Draw diagrams in pencil.**
- **Answer ALL questions.**
- **You must answer the questions in the spaces provided. Do not write on blank pages.**
- **If you need extra space for your answer(s), use the lined pages at the end of this book. Write the question number against your answer(s).**
- **Do all rough work in this book. Cross through any work you do not want to be marked.**

- **State the units of your answer where appropriate.**

## INFORMATION

- **The marks for questions are shown in brackets.**
- **The maximum mark for this paper is 20.**
- **You may ask for more answer paper, graph paper and tracing paper. These must be tagged securely to this answer book.**

## ADVICE

**In all calculations, show clearly how you work out your answer.**

**DO NOT TURN OVER UNTIL TOLD TO DO SO**

## SECTION A

**Answer ALL questions in the spaces provided.**

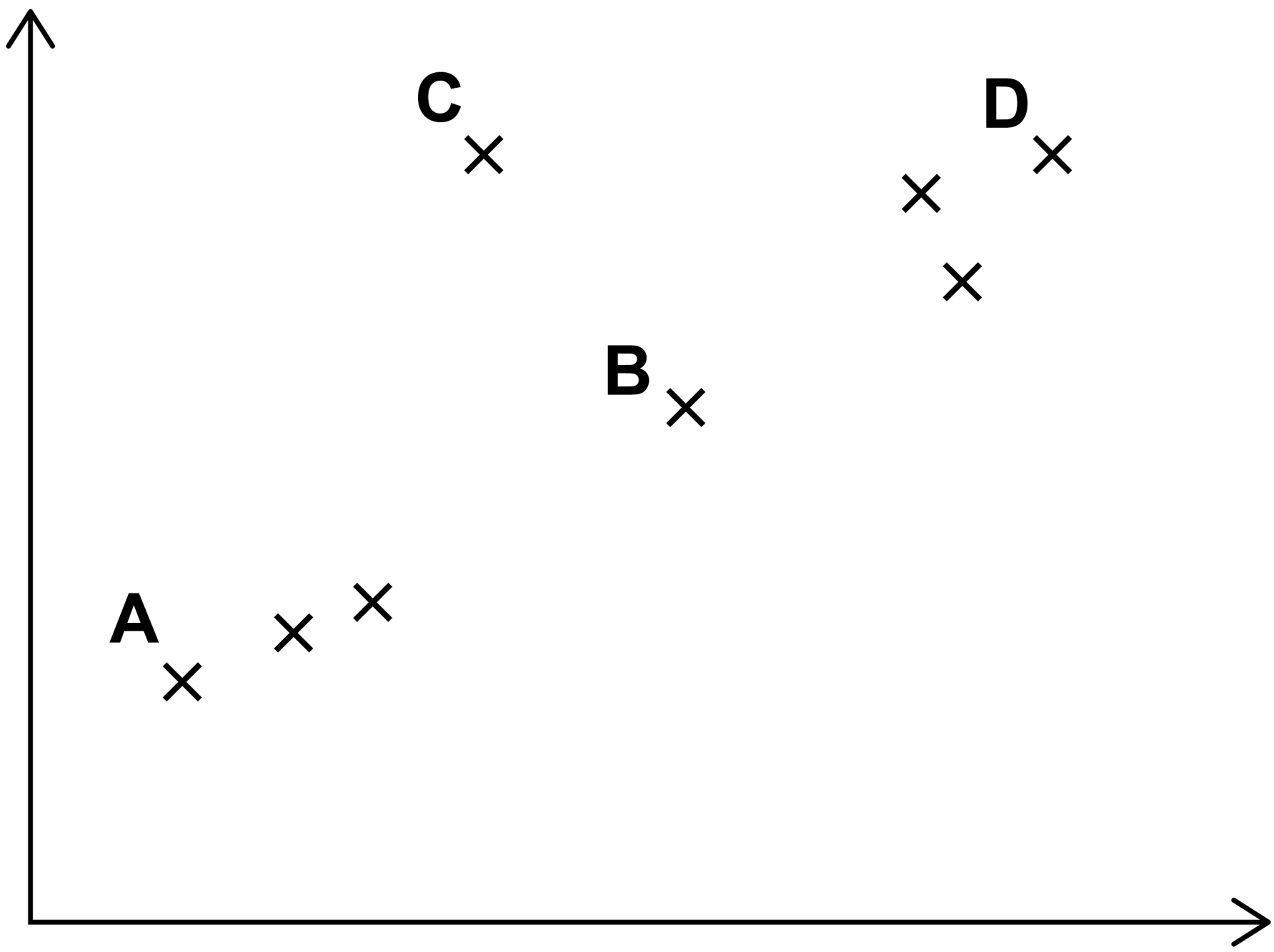

**1 Here is a scatter diagram.**

**Four of the points are labelled.**

**Which one of these points is an outlier?**

**Circle your answer. [1 mark]**

**A** **B** **C** **D**

**2** **Work out 942 795 – 350 823**
**[1 mark]**

**Answer** _____

**3**

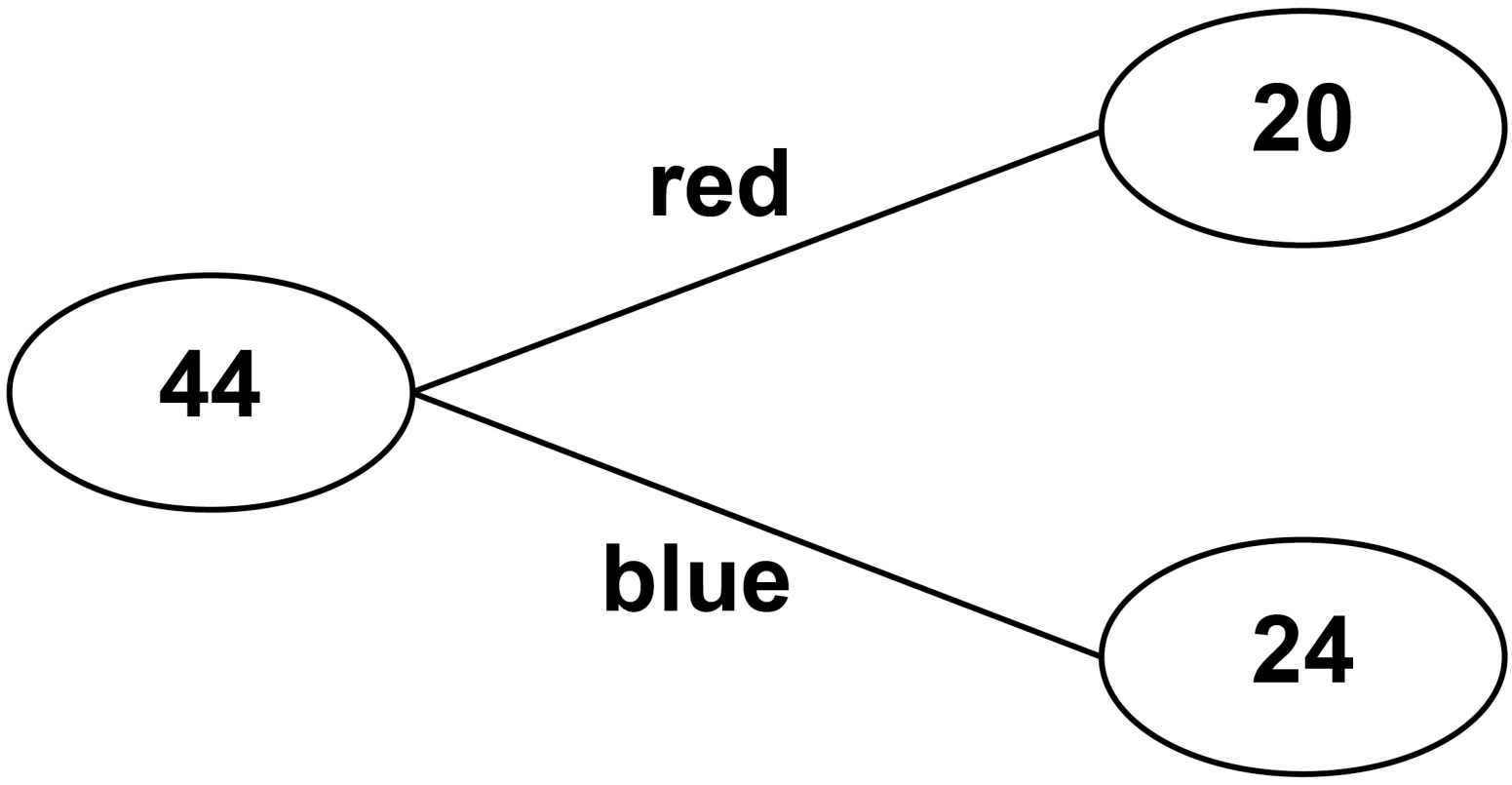

**The frequency tree shows information about the colour of 44 items.**

**One of the items is chosen at random.**

**Work out the probability that the item is BLUE.**

**Give your answer as a fraction in its simplest form. [2 marks]**

**Answer** _____

**[Turn over]**

**4** **Work out 19% of 150 [2 marks]**

**Answer** _____

**BLANK PAGE**

**[Turn over]**

**5**

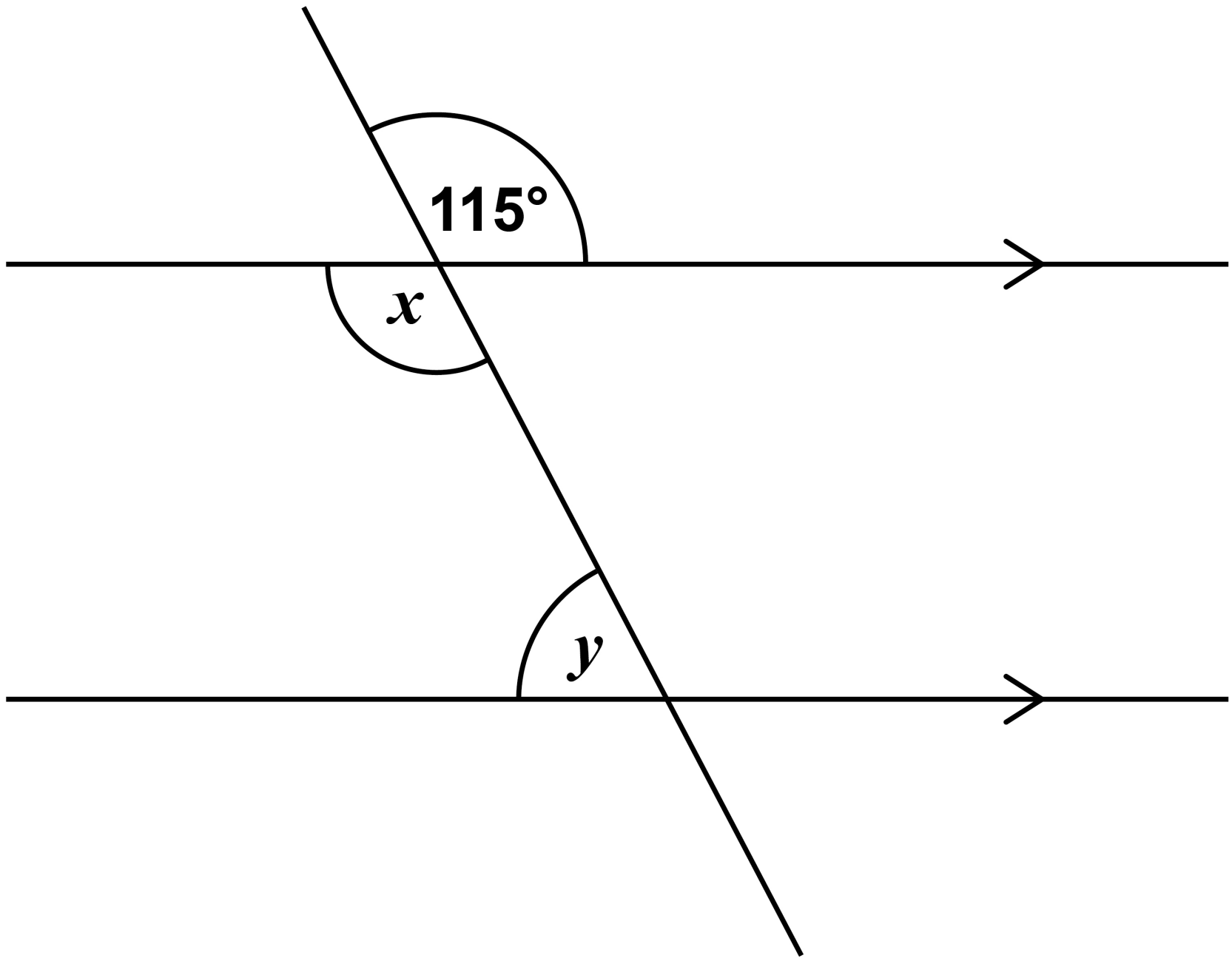


**The diagram is not drawn accurately.**

**Work out the size of angle $x$ and the size of angle $y$. [2 marks]**

$x =$ _____ °

$y =$ _____ °

$\frac{\quad}{8}$

[Turn over]

## SECTION B

**Answer ALL questions in the spaces provided.**

**6 BABY**

**Jo has a baby.**

**She calls the baby Ella.**

**BLANK PAGE**

**[Turn over]**

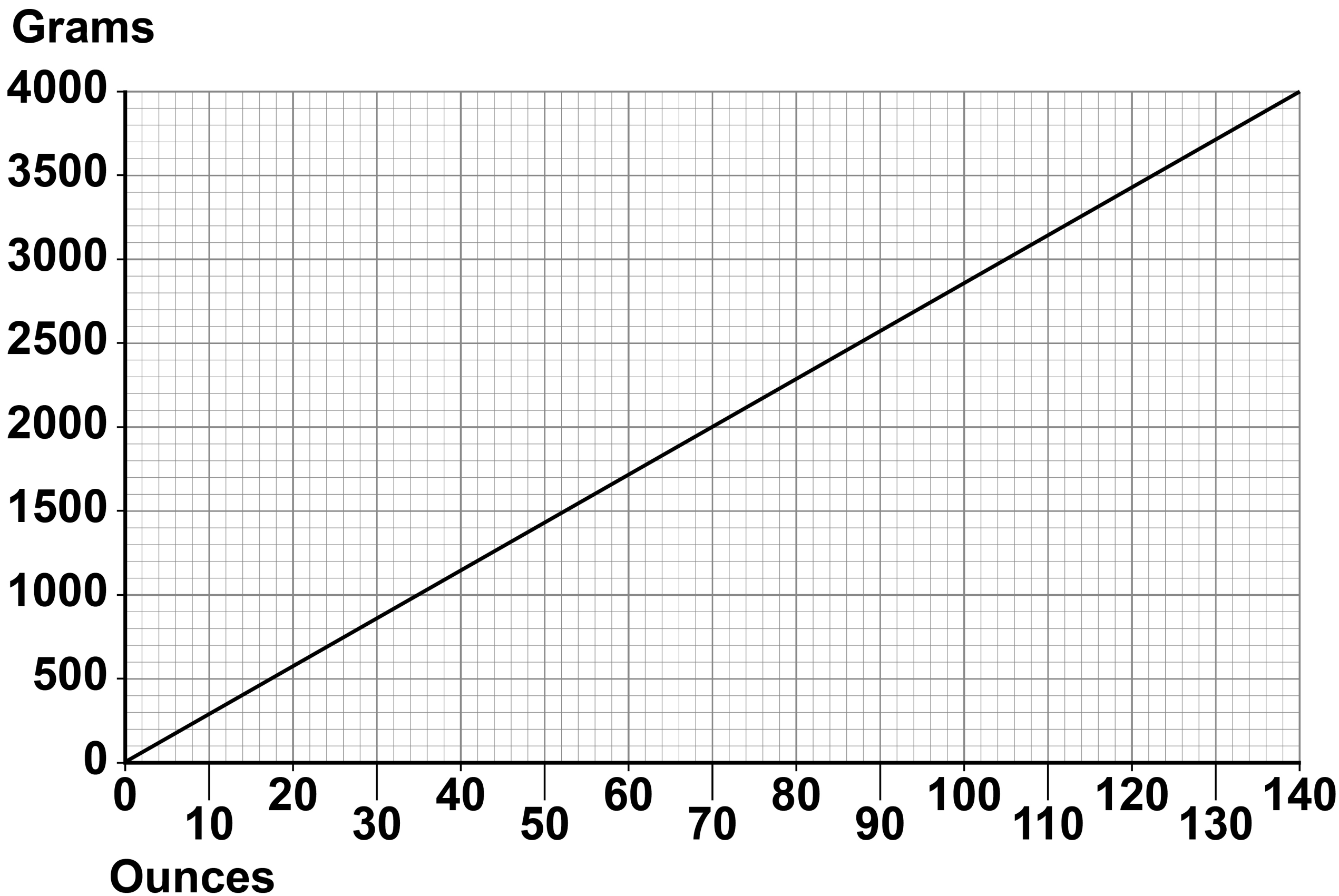

**6 (a) The graph, on the opposite page, can be used to convert between grams and ounces.**

**At birth, Ella weighed 3.5 kg**

**Did Ella weigh MORE THAN 8 pounds?**

**Use 1 pound = 16 ounces**

**You MUST show your working. [4 marks]**

Grams
4000
3500
3000
2500
2000
1500
1000
500
0
0
10
20
30
40
50
60
70
80
90
100
110
120
130
140
Ounces



[Turn over]

**6(b) Here are the birth weights of 7 other babies born on the same day as Ella.**

| Weight (kg) | 2.3 | 2.5 | 2.7 | 3.6 | 4 | 4 | 4 |
|---|---|---|---|---|---|---|---|

**Jo's mum says,**

**"Ella's weight of 3.5 kg is more than the average weight of the other 7 babies."**

**Jo says,**

**"It depends on which type of average you use."**

**Show that Jo is correct. [4 marks]**

[Turn over]

**6(c) Jo sees this special offer on a pack of nappies.**

| |
|---|
| $\frac{1}{3}$ off usual price |
| Nappies |
| Pack of 25 |
| Usual price £6.75 |

**Jo normally buys nappies that cost 21p each.**

**How much will Jo save PER NAPPY by buying this pack?**

**You MUST show your working.**
**[4 marks]**

Answer _____ p

**END OF QUESTIONS**

12

**Additional page, if required.**
**Write the question numbers in the left-hand margin.**

**Additional page, if required.**
**Write the question numbers in the left-hand margin.**

# BLANK PAGE

| For Examiner's Use | |
|---|---|
| Question | Mark |
| 1–5 | |
| 6 | |
| **TOTAL** | |

**Copyright information**

For confidentiality purposes, all acknowledgements of third-party copyright material are published in a separate booklet. This booklet is published after each live examination series and is available for free download from www.aqa.org.uk.

Permission to reproduce all copyright material has been applied for. In some cases, efforts to contact copyright-holders may have been unsuccessful and AQA will be happy to rectify any omissions of acknowledgements. If you have any queries please contact the Copyright Team.

Copyright © 2021 AQA and its licensors. All rights reserved.