A

AQA

Surname _____

Other Names _____

Centre Number _____

Candidate Number _____

Candidate Signature _____

I declare this is my own work.

GCSE

COMBINED SCIENCE: SYNERGY

F

Foundation Tier Paper 4 Physical Sciences

8465/4F

Time allowed: 1 hour 45 minutes

For this paper you must have:
- a ruler
- a protractor
- a scientific calculator
- the periodic table (enclosed)
- the Physics Equations Sheet (enclosed).

At the top of the page, write your surname and other names, your centre number, your candidate number and add your signature.

[Turn over]

JUN2284654F01

BLANK PAGE

INSTRUCTIONS

- Use black ink or black ball-point pen.
- Pencil should only be used for drawing.
- Answer ALL questions in the spaces provided. Do not write on blank pages.
- If you need extra space for your answer(s), use the lined pages at the end of this book. Write the question number against your answer(s).
- Do all rough work in this book. Cross through any work you do not want to be marked.
- In all calculations, show clearly how you work out your answer.

INFORMATION

- The maximum mark for this paper is 100.
- The marks for questions are shown in brackets.
- You are expected to use a calculator where appropriate.
- You are reminded of the need for good English and clear presentation in your answers.

DO NOT TURN OVER UNTIL TOLD TO DO SO

0 1

This question is about reactions of metals.

A student investigated the reactivity of three metals.

FIGURE 1 shows the order of reactivity of the three metals.

FIGURE 1

Decreasing reactivity ↓

Magnesium

Zinc

Copper

The student added each metal to three different metal sulfate solutions.

TABLE 1 shows some of the results.

TABLE 1

	Metal sulfate solution		
Metal	**Magnesium sulfate**	**Zinc sulfate**	**Copper sulfate**
Magnesium	✗		
Zinc	✗	✗	✓
Copper			✗

KEY

✓ reaction occurs

✗ no reaction

A more reactive metal displaces a less reactive metal from a compound.

0 1 . 1

Complete TABLE 1.

Use:

- ✓ **where a reaction occurs**
- ✗ **where there is no reaction.**

Use FIGURE 1. [2 marks]

0 1 . 2

Zinc reacts with copper sulfate to produce zinc sulfate and copper.

Complete the word equation for the reaction. [1 mark]

zinc + _____ ⟶ _____ + _____

[Turn over]

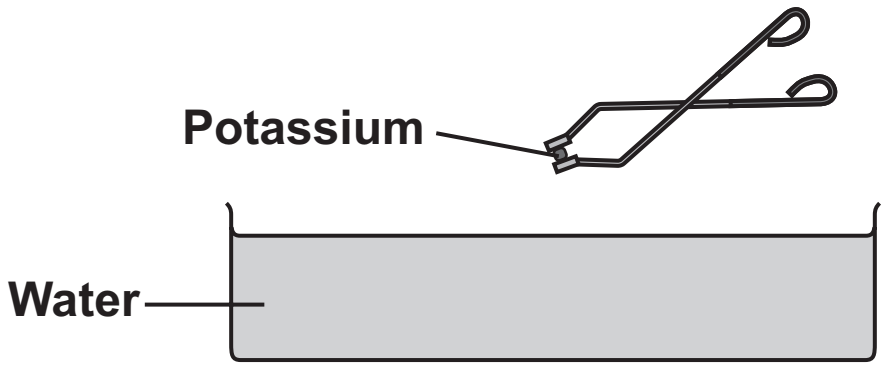

FIGURE 2

Potassium is in Group 1 of the periodic table.

A teacher demonstrated the reaction of potassium with water.

FIGURE 2 shows the apparatus.

0 1 . 3

What type of solution is formed when potassium reacts with water? [1 mark]

Tick (✓) ONE box.

☐ **Acidic**

☐ **Alkaline**

☐ **Neutral**

0 1 . 4

Which gas is produced when potassium reacts with water? [1 mark]

Tick (✓) ONE box.

☐ **Carbon dioxide**

☐ **Hydrogen**

☐ **Oxygen**

0 1 . 5

Give ONE observation seen when potassium is added to water. [1 mark]

_____

_____

_____

[Turn over]

0 1 . 6

Sodium is above potassium in Group 1 of the periodic table.

How does the reactivity of sodium compare with the reactivity of potassium? [1 mark]

Tick (✓) ONE box.

☐ **Sodium is less reactive than potassium.**

☐ **Sodium has the same reactivity as potassium.**

☐ **Sodium is more reactive than potassium.**

0 1 . 7

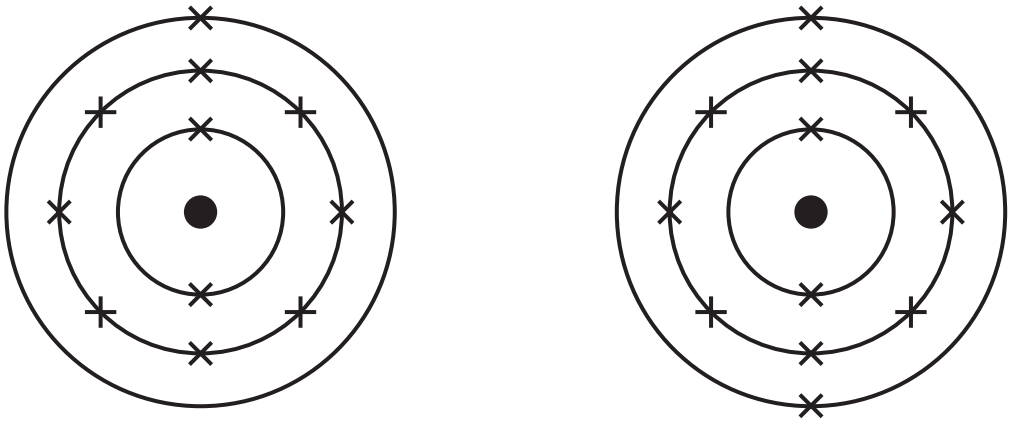

FIGURE 3

FIGURE 3 shows the electronic structure of two different atoms.

Sodium atom **Magnesium atom**

A sodium atom forms a Na^+ ion.

Which ion does a magnesium atom form? [1 mark]

Tick (✓) ONE box.

☐ **Mg+**

☐ **Mg−**

☐ **Mg^{2+}**

☐ **Mg^{2-}**

8

0 2

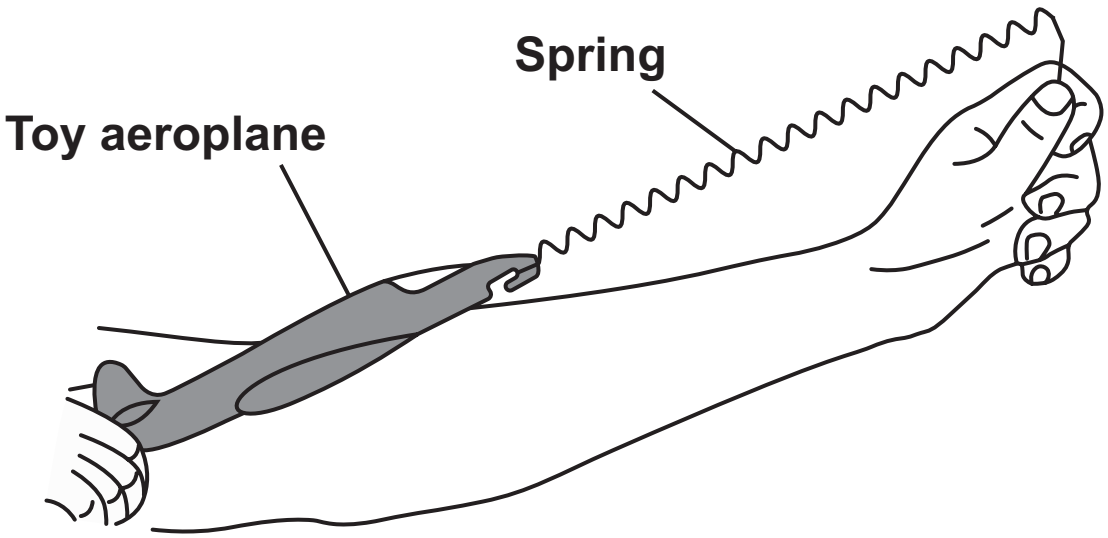

FIGURE 4

FIGURE 4 shows a student launching a toy aeroplane.

The student pulls on the aeroplane to stretch the spring and then lets go of the aeroplane.

0 2 . 1

Give ONE factor that would affect how high the aeroplane goes. [1 mark]

_____

_____

_____

0 2 . 2

The extension of the spring is 0.20 m.

Calculate the elastic potential energy stored by the spring.

spring constant = 27 N/m

Use the equation:

elastic potential energy = 0.5 × spring constant × (extension)^2

[2 marks]

_____

_____

_____

_____

_____

_____

Elastic potential energy = _____ J

[Turn over]

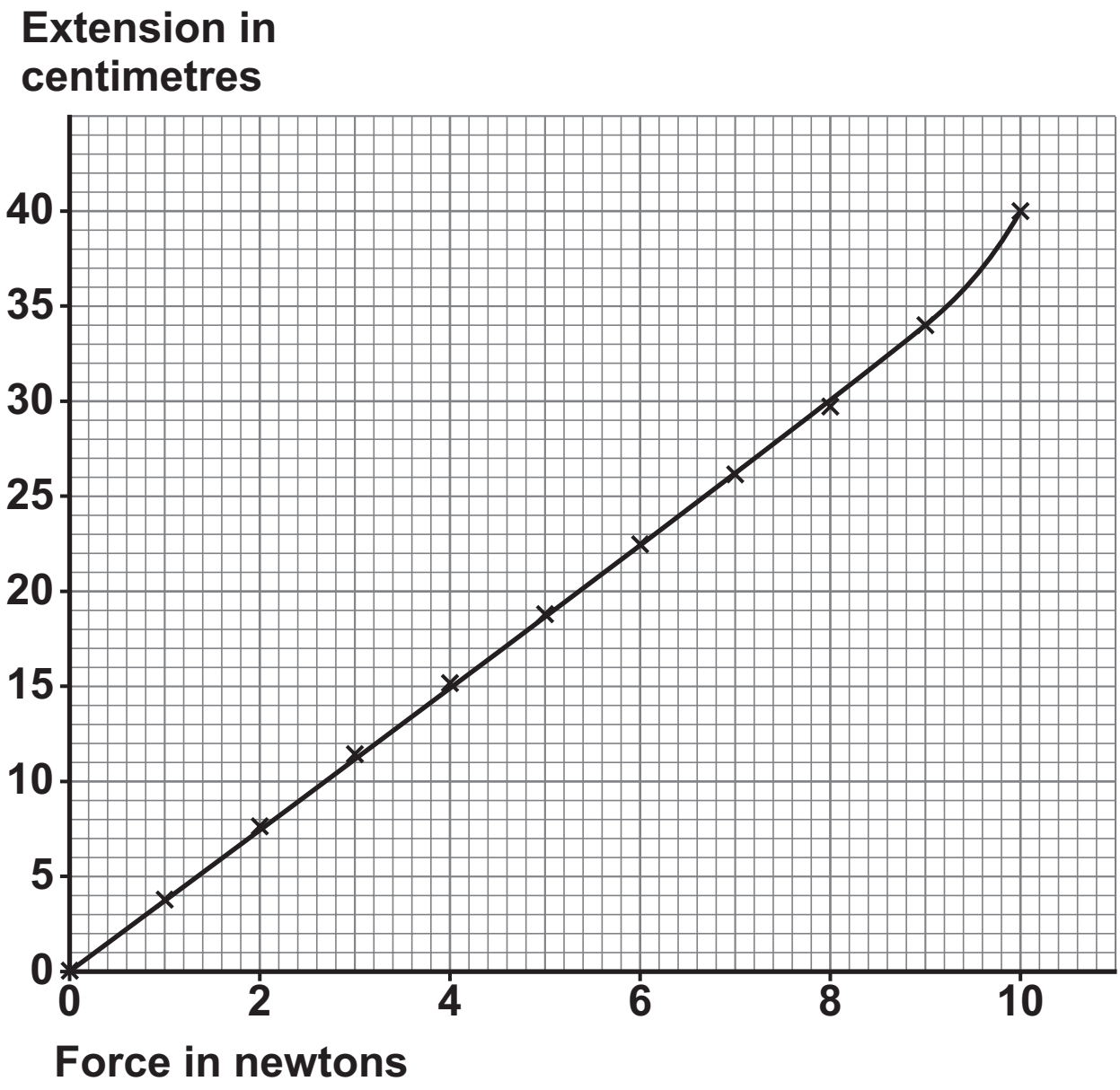

FIGURE 5

A student investigated how the extension of the spring varied as the force on the spring was increased.

FIGURE 5 shows the results.

0 2 . 3

What is a correct conclusion about the relationship between force and extension from 0 to 9 N? [1 mark]

Tick (✓) ONE box.

☐ **Force and extension are inversely proportional.**

☐ **Force and extension have a linear relationship.**

☐ **Force and extension show a negative correlation.**

[Turn over]

0 2 . 4

The spring in FIGURE 5 was stretched inelastically.

What was the extension when the spring was at the limit of proportionality? [2 marks]

Tick (✓) ONE box.

☐ **9 cm**

☐ **34 cm**

☐ **40 cm**

Give a reason for your answer.

_____

_____

_____

_____

_____

_____

0 2 . 5

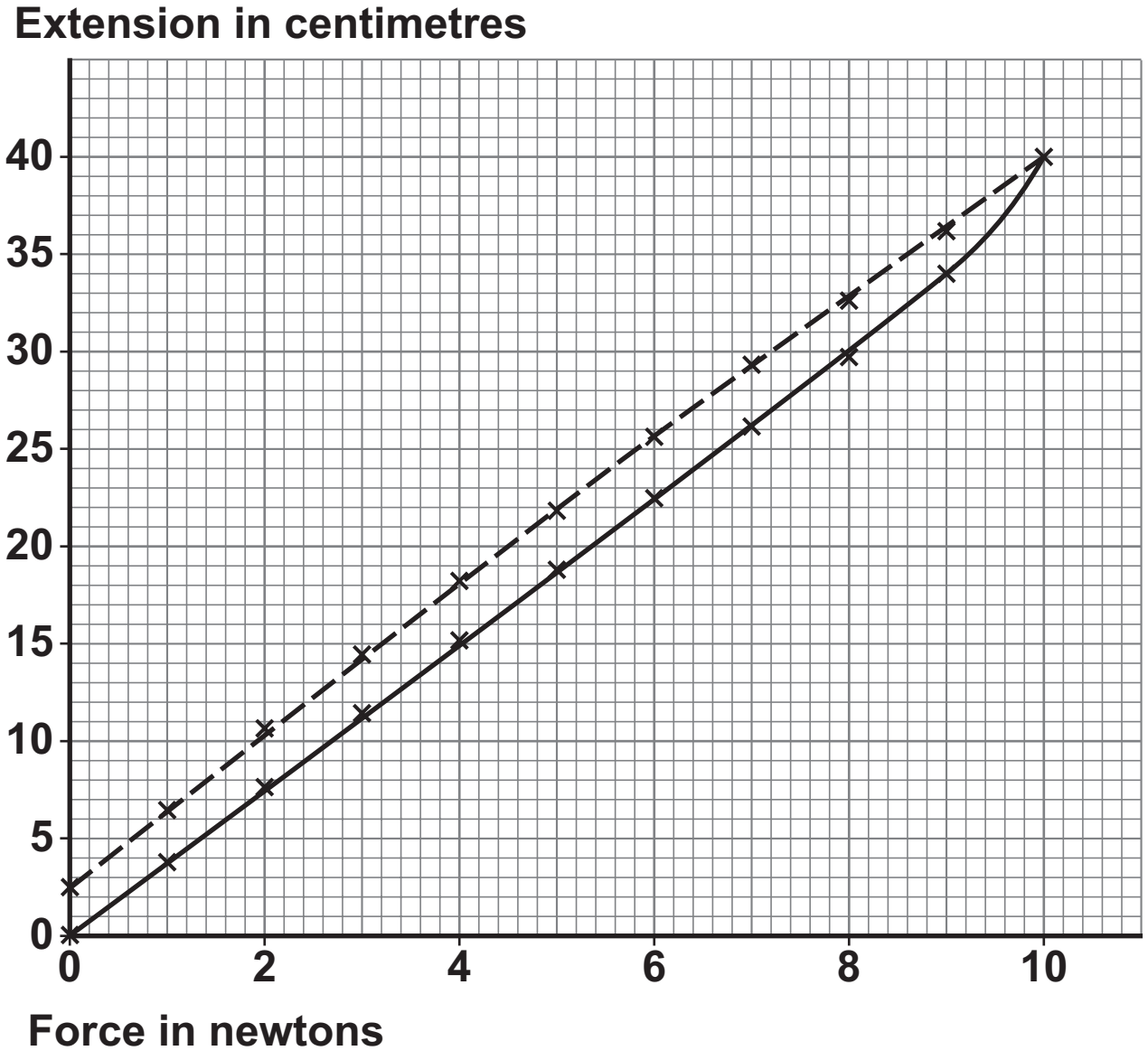

FIGURE 6

FIGURE 6 shows what happened to the extension of the spring as the force was decreased.

[Turn over]

Describe what happened to the spring as the force was decreased from 10 N to 0 N. [2 marks]

8

BLANK PAGE

[Turn over]

0 3

This question is about ammonium chloride.

Ammonium chloride (NH_4Cl) decomposes to produce ammonia (NH_3) and hydrogen chloride (HCl).

The reaction is reversible.

The equation for the reaction is:

$$NH_4Cl(s) \rightleftharpoons NH_3(g) + HCl(g)$$

0 3 . 1

What is the state of hydrogen chloride in this reaction?
[1 mark]

Tick (✓) ONE box.

☐ **Aqueous**

☐ **Gas**

☐ **Liquid**

☐ **Solid**

0 3 . 2

How does the equation show that the reaction is reversible? [1 mark]

_____

_____

_____

0 3 . 3

What is the total number of atoms in the formula NH_4Cl? [1 mark]

Tick (✓) ONE box.

☐ **3**

☐ **4**

☐ **5**

☐ **6**

0 3 . 4

When does a reversible reaction reach dynamic equilibrium? [1 mark]

Tick (✓) ONE box.

- [ ] **When the forward reaction is slower than the reverse reaction.**
- [ ] **When the forward reaction and the reverse reaction have the same rate.**
- [ ] **When the forward reaction is faster than the reverse reaction.**

0 3 . 5

How must the apparatus for the reaction be designed so that dynamic equilibrium can be reached? [1 mark]

Tick (✓) ONE box.

☐ **So all of the substances can escape.**

☐ **So none of the substances can escape.**

☐ **So only ammonia and hydrogen chloride can escape.**

[Turn over]

0 3 . 6

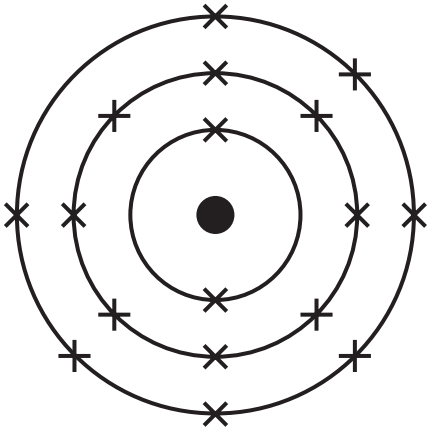

FIGURE 7

FIGURE 7 represents the electronic structure of a chlorine atom (Cl).

Which diagram represents the electronic structure of a chloride ION (Cl^-)? [1 mark]

Tick (✓) ONE box.

☐ 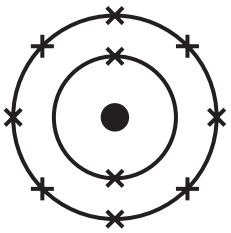

☐ 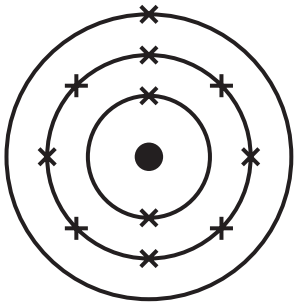

☐ 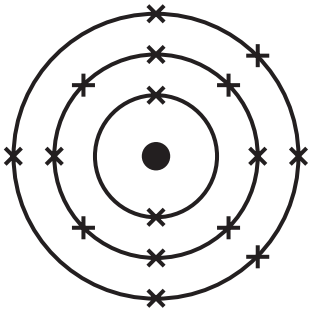

☐ 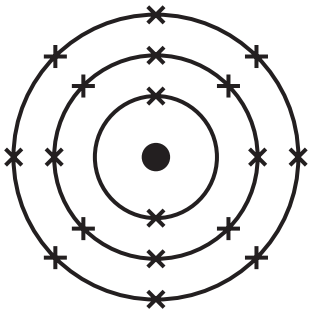

[Turn over]

0 3 . 7

Ammonia has the formula NH_3

Calculate the percentage (%) by mass of nitrogen (N) in NH_3

Relative atomic mass (A_r): N = 14

Relative formula mass (M_r): NH_3 = 17

Give your answer to 2 significant figures. [3 marks]

_____

_____

_____

_____

_____

_____

_____

_____

_____

Percentage (2 significant figures) _____ %

FIGURE 8 represents ammonia.

FIGURE 8

```
H — N — H
      |
      H
```

0 3 . 8

What does '—' represent in FIGURE 8? [1 mark]

_____

_____

_____

0 3 . 9

What type of particle is ammonia? [1 mark]

Tick (✓) ONE box.

☐ **Atom**

☐ **Ion**

☐ **Molecule**

11

0 4

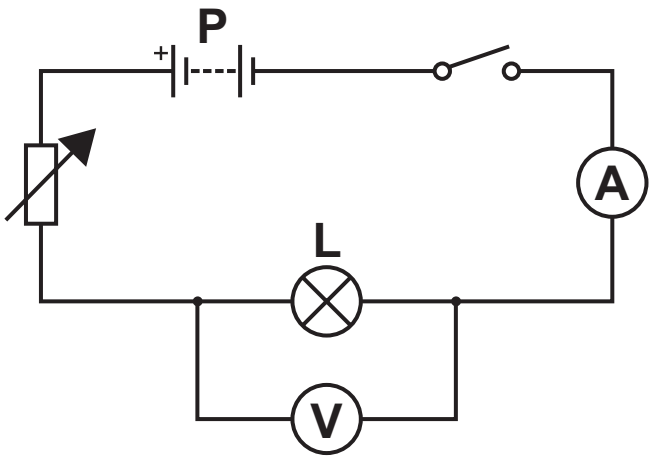

FIGURE 9

Two students investigated how the current in filament lamp L varied with the potential difference across the lamp.

FIGURE 9 shows the circuit used.

0 4 . 1

What is component P? [1 mark]

Tick (✓) ONE box.

☐ **Battery**

☐ **Cell**

☐ **Fuse**

0 4 . 2

The resistance of the variable resistor is increased.

How does increasing the resistance of the variable resistor affect the reading on the ammeter? [1 mark]

Tick (✓) ONE box.

☐ **The ammeter reading decreases.**

☐ **The ammeter reading stays the same.**

☐ **The ammeter reading increases.**

[Turn over]

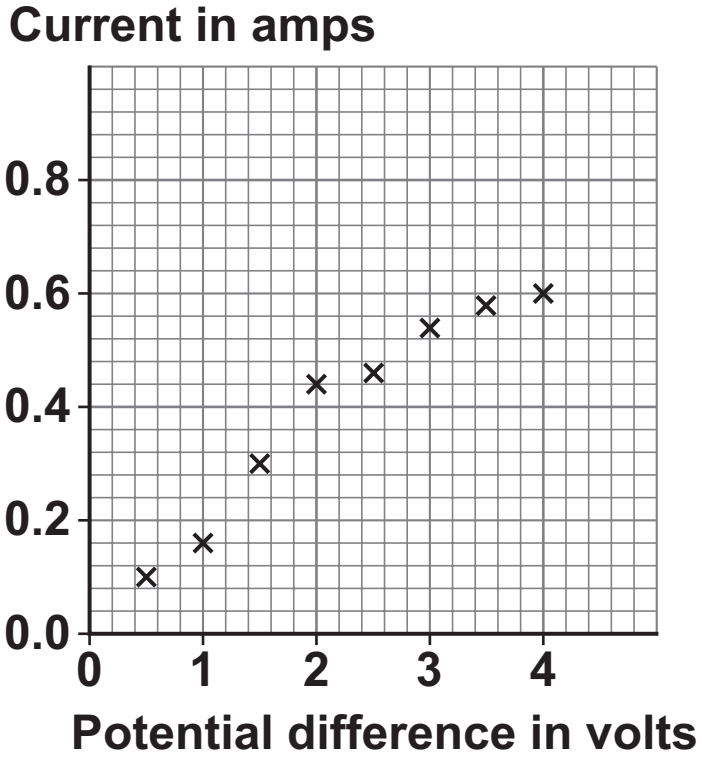

FIGURE 10

FIGURE 10 shows the results.

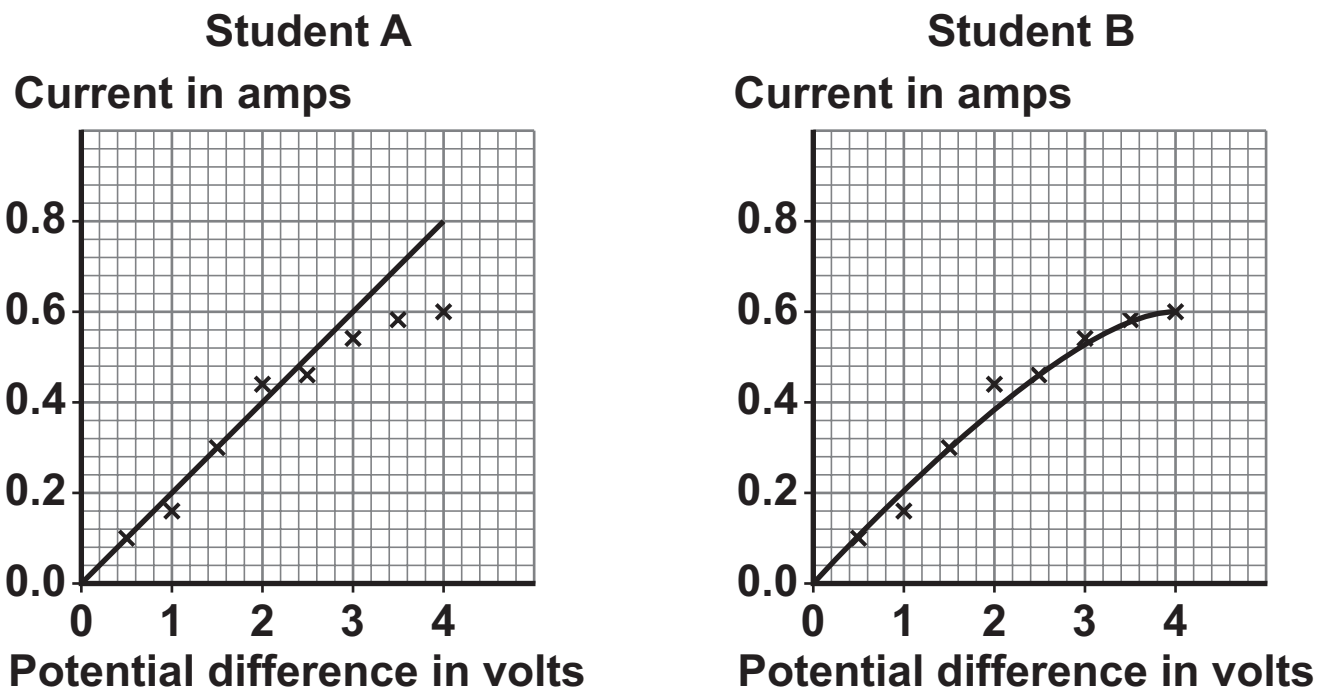

FIGURE 11

FIGURE 11 shows the line of best fit drawn by each student.

0 4 . 3

Explain why student B's line of best fit is correct. [2 marks]

_____

_____

_____

_____

_____

_____

0 4 . 4

What type of error will have caused the point at 2 V to be above the line of best fit? [1 mark]

Tick (✓) ONE box.

☐ **A random error**

☐ **A systematic error**

☐ **A zero error**

0 4 . 5

When the potential difference across the filament lamp is 1.5 V, the current in the lamp is 0.3 A.

Calculate the resistance of the filament lamp.

Use the equation:

$$\text{resistance} = \frac{\text{potential difference}}{\text{current}}$$ **[2 marks]**

_____

_____

_____

_____

_____

_____

Resistance = _____ Ω

0 4 . 6

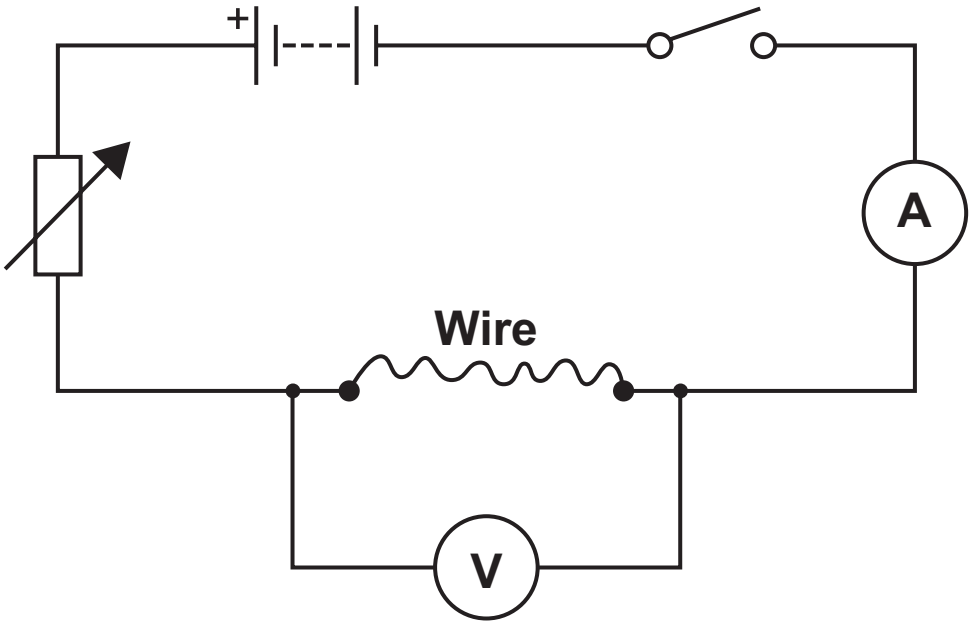

FIGURE 12

The students investigated how the length of a wire affects the resistance of the wire.

FIGURE 12 shows the circuit used.

The temperature of the wire was kept constant.

Identify the variables in the investigation. [3 marks]

Tick (✓) ONE box in EACH row.

Variable	Control variable	Dependent variable	Independent variable
Length of the wire			
Resistance of the wire			
Temperature of the wire			

10

[Turn over]

0 5

This question is about solutions.

0 5 . 1

0.4 dm^3 of a solution contains 24 g of solute.

Calculate the concentration of the solution.

Use the equation:

$$\text{concentration} = \frac{\text{mass of solute}}{\text{volume of solution}}$$ **[2 marks]**

_____

_____

_____

_____

_____

_____

Concentration = _____ g/dm^3

0 5 . 2

What is meant by a 'solute'? [1 mark]

_____

_____

_____

0 5 . 3

Sugar solution X and sugar solution Y have different concentrations.

A student investigated which solution had the higher concentration.

The student evaporated sugar solution at a temperature of 40 °C until only sugar remained.

FIGURE 13 shows the equipment used.

FIGURE 13

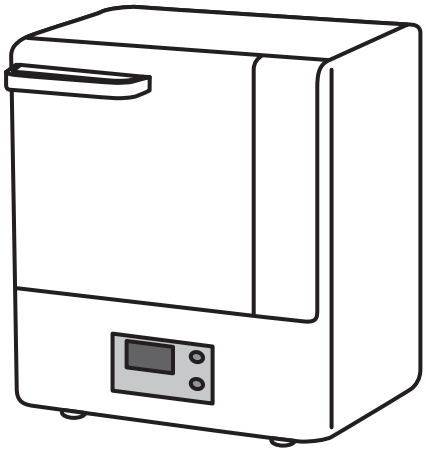

Oven

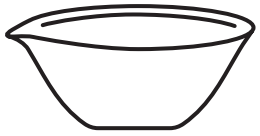

Evaporating dish

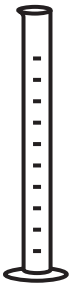

Measuring cylinder

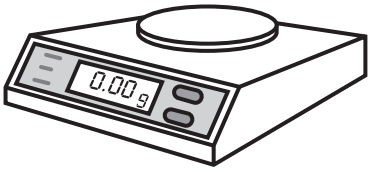

Balance

[Turn over]

Plan a method to show if sugar solution X or sugar solution Y has the higher concentration. [6 marks]

0 5 . 4

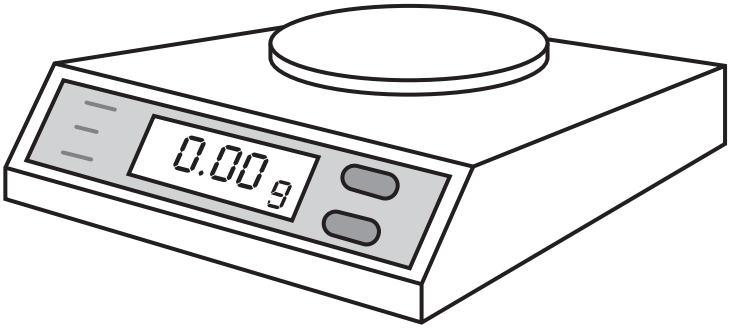

FIGURE 14

FIGURE 14 shows the balance.

The resolution is the smallest change in the quantity being measured that a measuring instrument can show.

What is the resolution of the balance? [1 mark]

Tick (✓) ONE box.

☐ **0.01 g**

☐ **0.10 g**

☐ **1.00 g**

10

[Turn over]

0 6

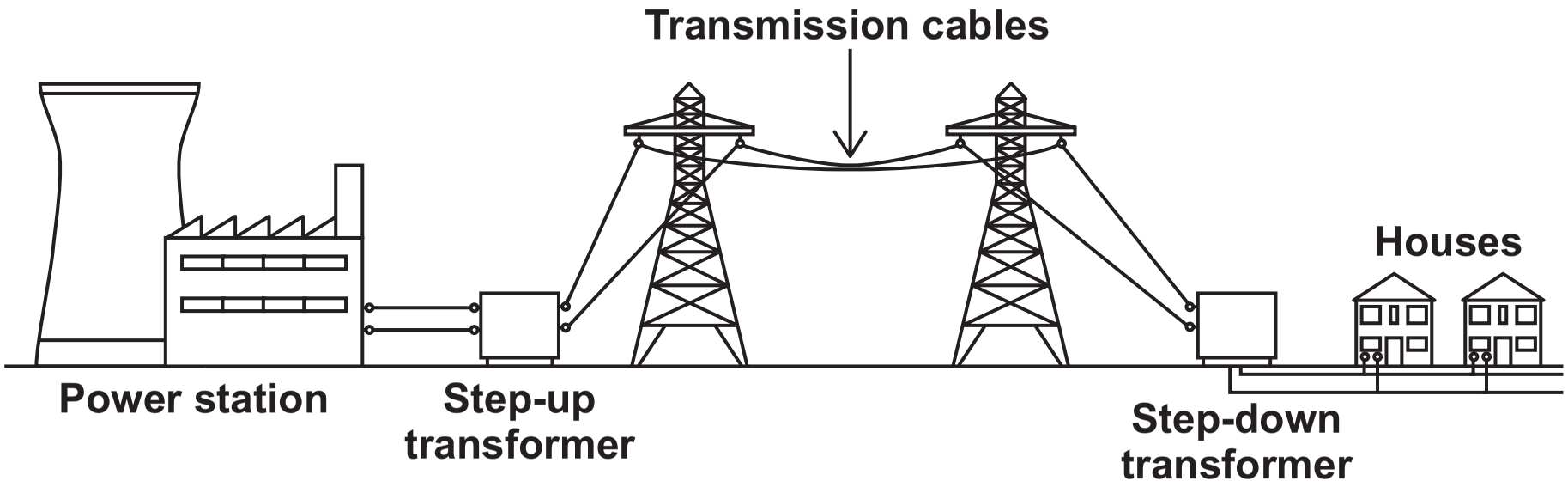

FIGURE 15

FIGURE 15 shows how the National Grid connects a power station to houses.

The National Grid transfers electrical power efficiently from power stations to houses.

0 6 . 1

The step-down transformer supplies mains electricity to the houses.

Complete the sentence.

Choose the answer from the list. [1 mark]

charge

current

potential difference

resistance

The step-down transformer decreases the

_____ .

[Turn over]

FIGURE 16 shows an electric kettle plugged into a socket in a house.

FIGURE 16

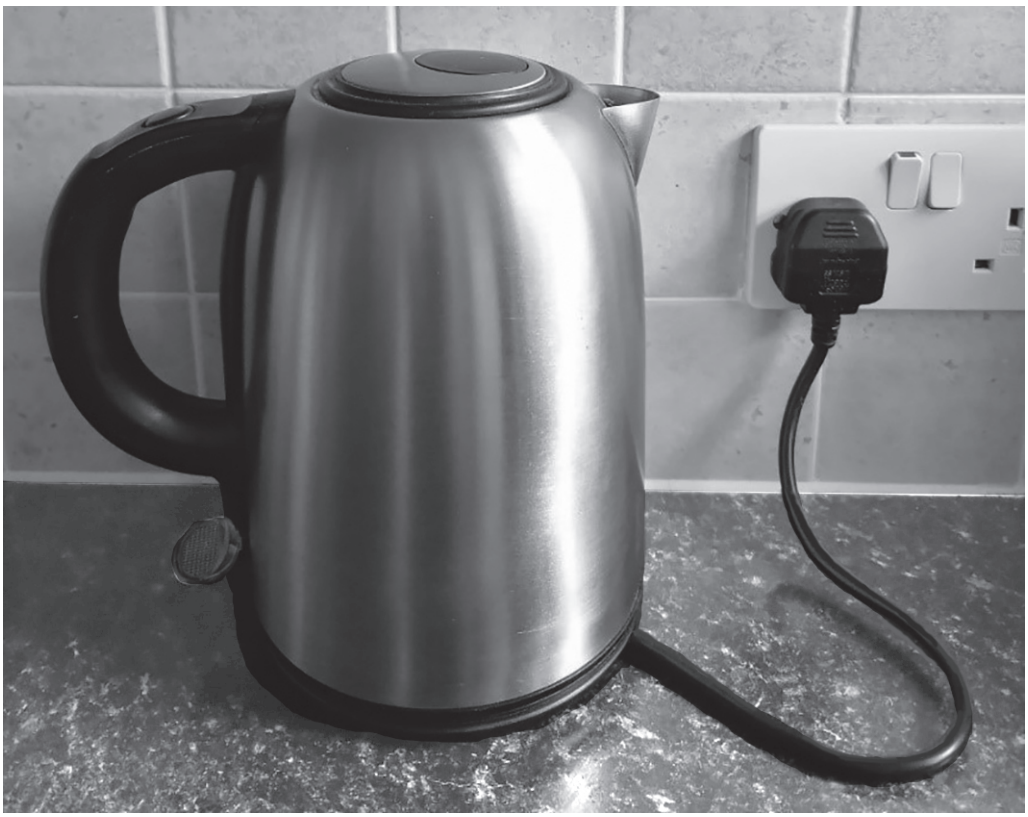

0 6 . 2

The cable connecting the kettle to the socket is a three-core cable.

The insulation on each wire is a different colour.

Draw ONE line from each wire to the colour of insulation.
[3 marks]

WIRE	COLOUR OF INSULATION
Earth	Blue
	Brown
Live	Green and yellow
	Purple
Neutral	Yellow and brown

[Turn over]

Use the Physics Equations Sheet to answer questions 06.3 and 06.4.

0 6 . 3

Which equation links charge flow (*Q*), energy (*E*) and potential difference (*V*)? [1 mark]

Tick (✓) ONE box.

☐ $E = \frac{Q}{V}$

☐ $E = \frac{Q}{V^2}$

☐ $E = Q^2V$

☐ $E = QV$

0 6 . 4

The kettle is switched on to heat some water.

The energy transferred to the heating element in the kettle is 260 000 J.

The potential difference across the heating element is 1.3 V.

Calculate the charge flow in the heating element.
[3 marks]

_____

_____

_____

_____

_____

_____

_____

_____

_____

Charge flow = _____ C

8

[Turn over]

0 7

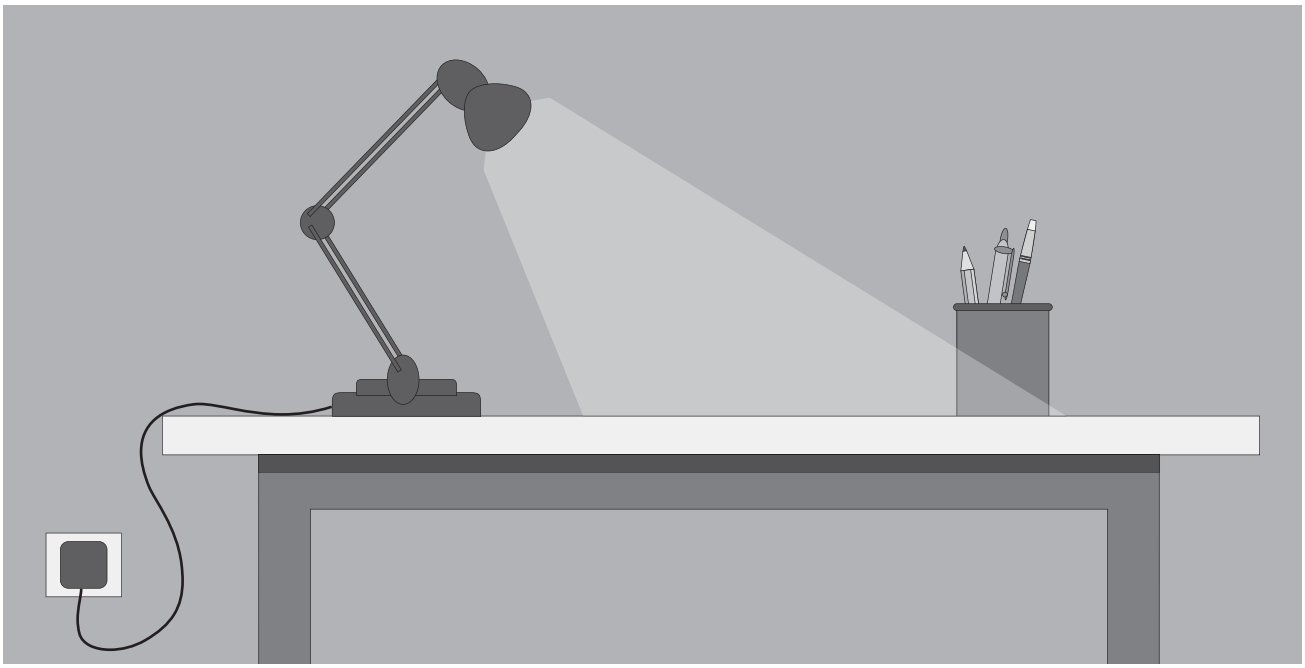

FIGURE 17

FIGURE 17 shows a desk lamp connected to the mains electricity supply.

0 7 . 1

The desk lamp is fitted with a high-efficiency LED bulb.

What does 'high-efficiency' mean? [1 mark]

Tick (✓) ONE box.

☐ **A large proportion of the total energy input is destroyed.**

☐ **A large proportion of the total energy input is usefully transferred.**

☐ **A large proportion of the total energy input is wasted.**

0 7 . 2

The LED bulb wastes energy as thermal energy.

How does the thermal energy affect the temperature of its surroundings? [1 mark]

_____

_____

_____

0 7 . 3

The output power of the lamp is 2.8 W.

Calculate the energy transferred by the lamp in 60 seconds.

Use the equation:

energy transferred = power × time [2 marks]

_____

_____

_____

_____

_____

Energy transferred = _____ J

[Turn over]

0 7 . 4

Mains electricity can be dangerous.

TABLE 2 shows information about the effects of different electrical supplies on the human body.

TABLE 2

Effect on the human body	Minimum current needed to cause pain in milliamps	
	50 Hz ac supply	10 000 Hz ac supply
Mild pain	10	45
Moderate pain	15	65
Severe pain	20	80

ac is alternating current.

Compare the effects on the human body of 50 Hz ac with 10 000 Hz ac.

Use data from TABLE 2. [4 marks]

8

[Turn over]

0 8

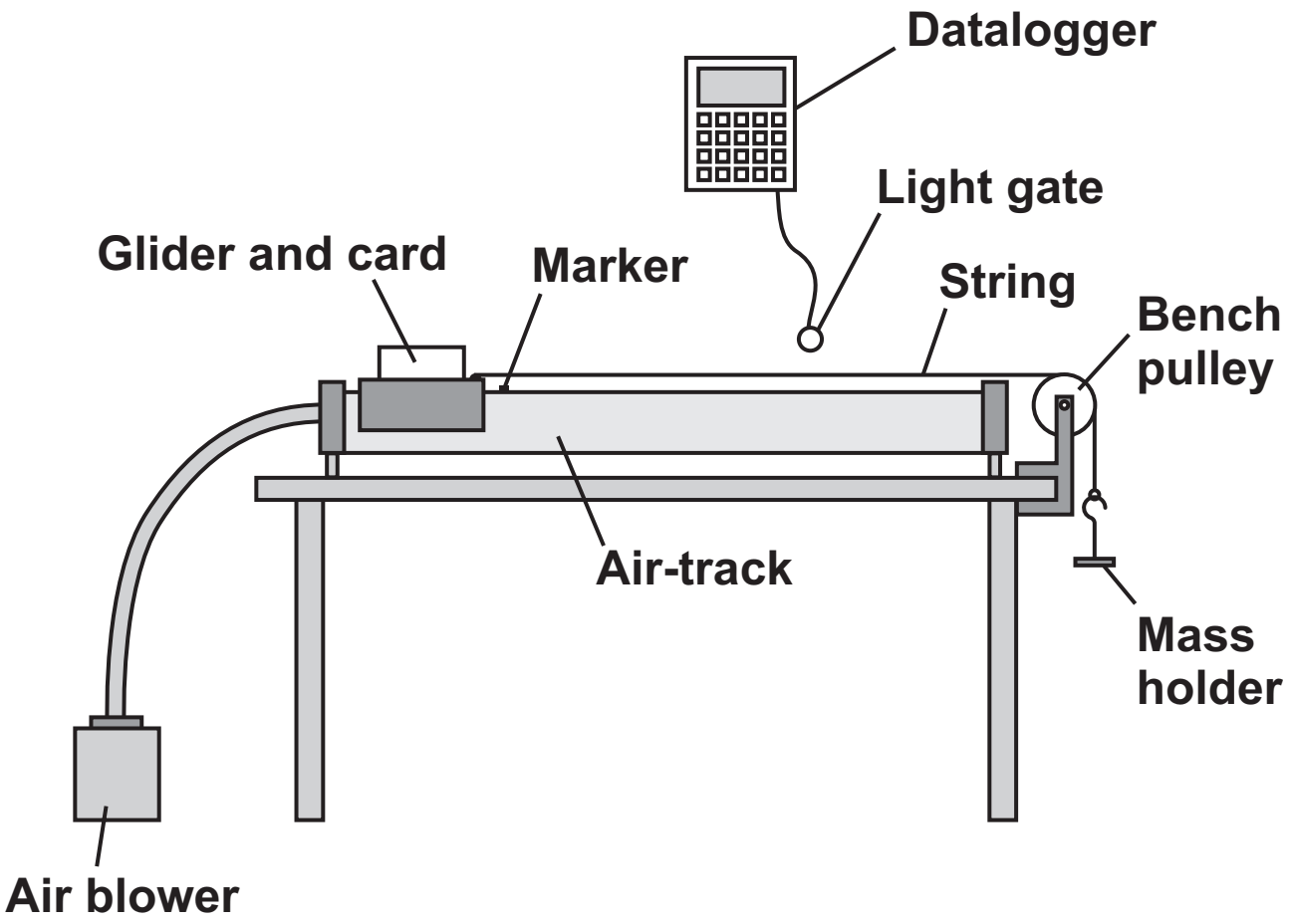

FIGURE 18

A student investigated how the acceleration of a glider varied with the force causing the acceleration.

FIGURE 18 shows the equipment used.

The air blower allows the glider to move along the air-track with almost no friction.

This is the method used.

1. **Line up the front of the glider with the marker.**

2. **Release the glider.**

3. **Record the velocity as the glider passes through the light gate.**

4. **Repeat steps 1 to 3 using different masses on the mass holder.**

The student calculated the weight of each mass to determine the force causing the acceleration.

0 8 . 1

Which measurements does the datalogger need to calculate the velocity of the glider? [1 mark]

Tick (✓) ONE box.

- [ ] **The length of the card and the time taken to pass the light gate**
- [ ] **The length of the string and the length of the card**
- [ ] **The length of the string and the mass of the glider**
- [ ] **The mass of the glider and the time taken to pass the light gate**

[Turn over]

TABLE 3 shows one set of results from the investigation.

TABLE 3

Mass on holder in kilograms	Change in velocity in m/s	Time in seconds
0.025	0.50	0.40

0 8 . 2

Calculate the acceleration of the glider.

Use the equation:

$$\text{acceleration} = \frac{\text{change in velocity}}{\text{time taken}}$$ **[2 marks]**

_____

_____

_____

_____

_____

_____

Acceleration = _____ m/s^2

BLANK PAGE

[Turn over]

0 8 . 3

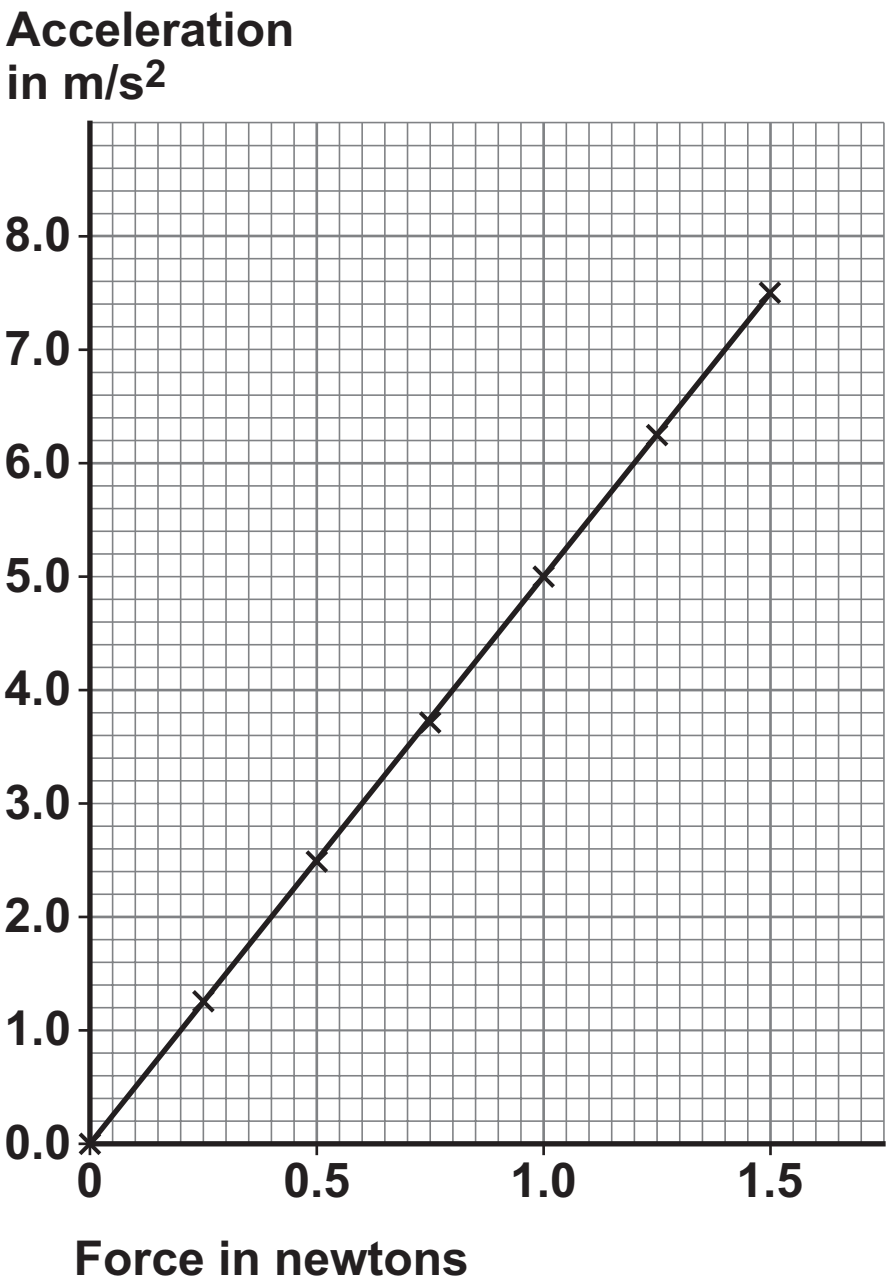

FIGURE 19

FIGURE 19 shows the results.

What conclusion can the student make from the results in FIGURE 19?

Give a reason for your answer. [2 marks]

Conclusion _____

_____

_____

Reason _____

_____

_____

[Turn over]

0 8 . 4

The 0.025 kg mass dropped through a height of 0.60 m.

Calculate the change in gravitational potential energy of this mass.

gravitational field strength = 9.8 N/kg

Use the equation:

gravitational potential energy = mass × gravitational field strength × height

[2 marks]

_____

_____

_____

_____

_____

_____

Change in gravitational potential energy = _____ J

0 8 . 5

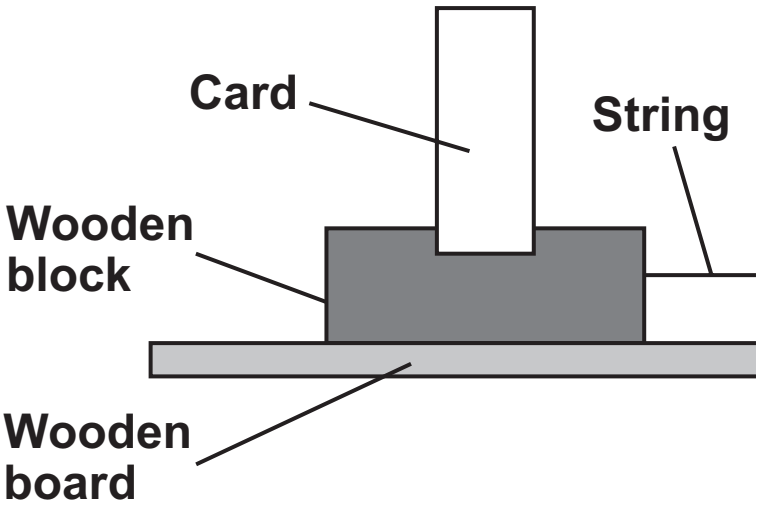

FIGURE 20

Another student used a wooden block pulled along a wooden board instead of a glider on an air-track.

FIGURE 20 shows the wooden block.

[Turn over]

How would the friction between the wooden block and the wooden board compare with the friction between the glider and the air-track? [1 mark]

Tick (✓) ONE box.

☐ **The friction between the wooden block and the wooden board would be lower.**

☐ **The friction between the wooden block and the wooden board would be the same.**

☐ **The friction between the wooden block and the wooden board would be greater.**

8

BLANK PAGE

[Turn over]

0 9

The stopping distance of a vehicle depends on the thinking distance and the braking distance.

0 9 . 1

What is meant by 'braking distance'? [1 mark]

_____

_____

_____

The braking distance of a vehicle depends on the mass of the vehicle.

Use the Physics Equations Sheet to answer questions 09.2 and 09.3.

0 9 . 2

Write down the equation which links gravitational field strength (*g*), mass (*m*) and weight (*W*). [1 mark]

_____

_____

_____

0 9 . 3

Calculate the mass of a vehicle with a weight of 14 700 N.

gravitational field strength = 9.8 N/kg [3 marks]

Mass = _____ kg

[Turn over]

BLANK PAGE

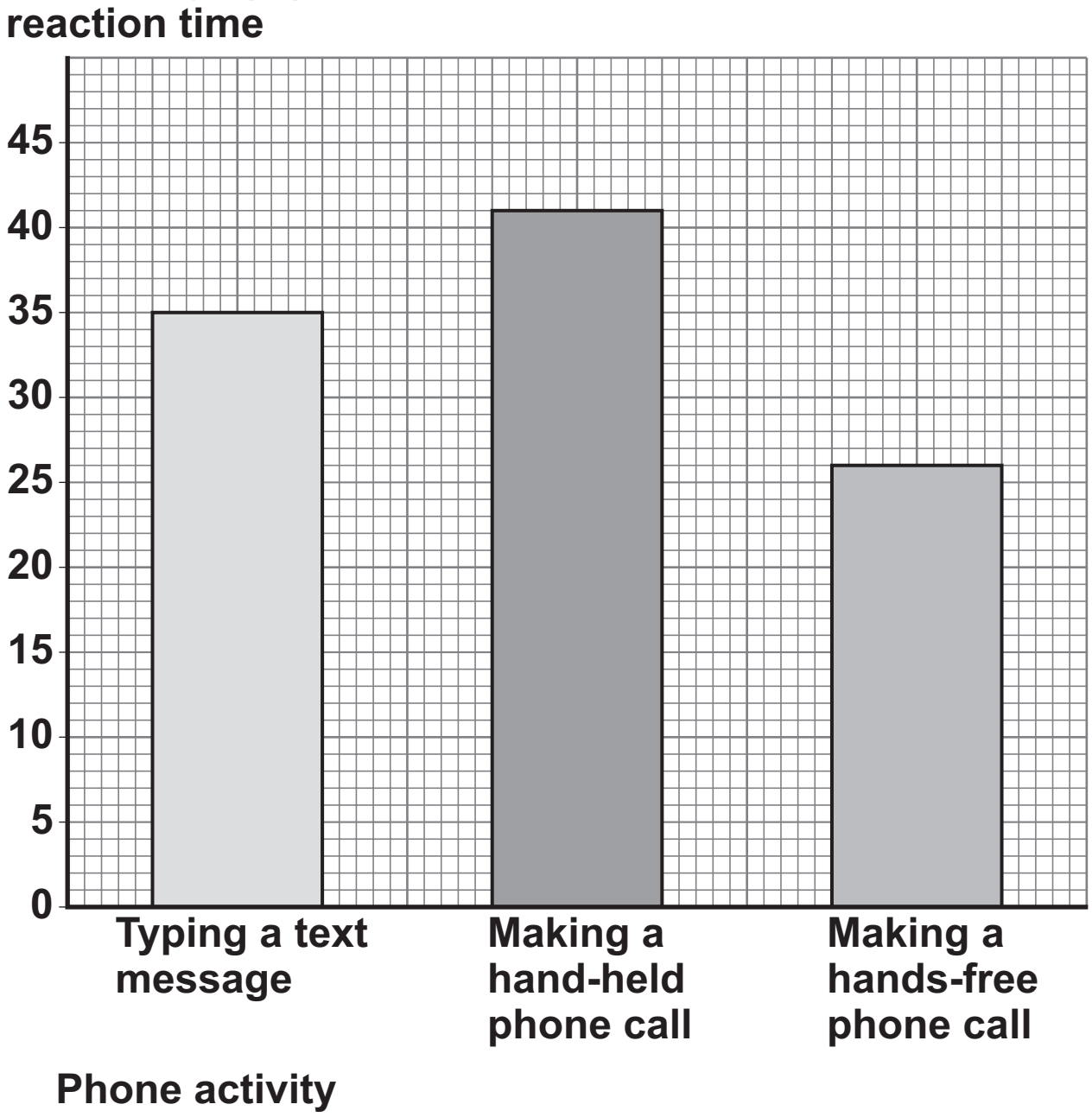

FIGURE 21

The thinking distance travelled by a vehicle depends on the reaction time of the driver.

Using a mobile phone increases a driver's reaction time.

A mobile phone can be used in these ways:

- **typing a text message**
- **making a phone call while holding the phone**
- **making a hands-free phone call using the car's audio system.**

FIGURE 21, on page 60, shows how different activities using a mobile phone affect a driver's reaction time.

[Turn over]

Percentage (%) increase in reaction time
45
40
35
30
25
20
15
10
5
0
Typing a text message
Making a hand-held phone call
Making a hands-free phone call
Phone activity

0 9 . 4

The reaction time of a typical driver is 0.50 s.

Calculate the reaction time of a typical driver typing a text message while driving. [3 marks]

_____

_____

_____

_____

_____

_____

_____

_____

_____

Reaction time = _____ s

[Turn over]

0 9 . 5

The legal alcohol limit is the maximum amount of alcohol a person can have in the bloodstream and still legally drive.

The reaction time of a typical driver at the legal alcohol limit is increased by 12%.

A student suggests that it should be illegal to use a mobile phone in any way while driving.

Explain how the information in FIGURE 21, on page 60, supports the student's suggestion. [4 marks]

_____

_____

_____

_____

_____

_____

_____

_____

_____

_____

12

BLANK PAGE

[Turn over]

1 0

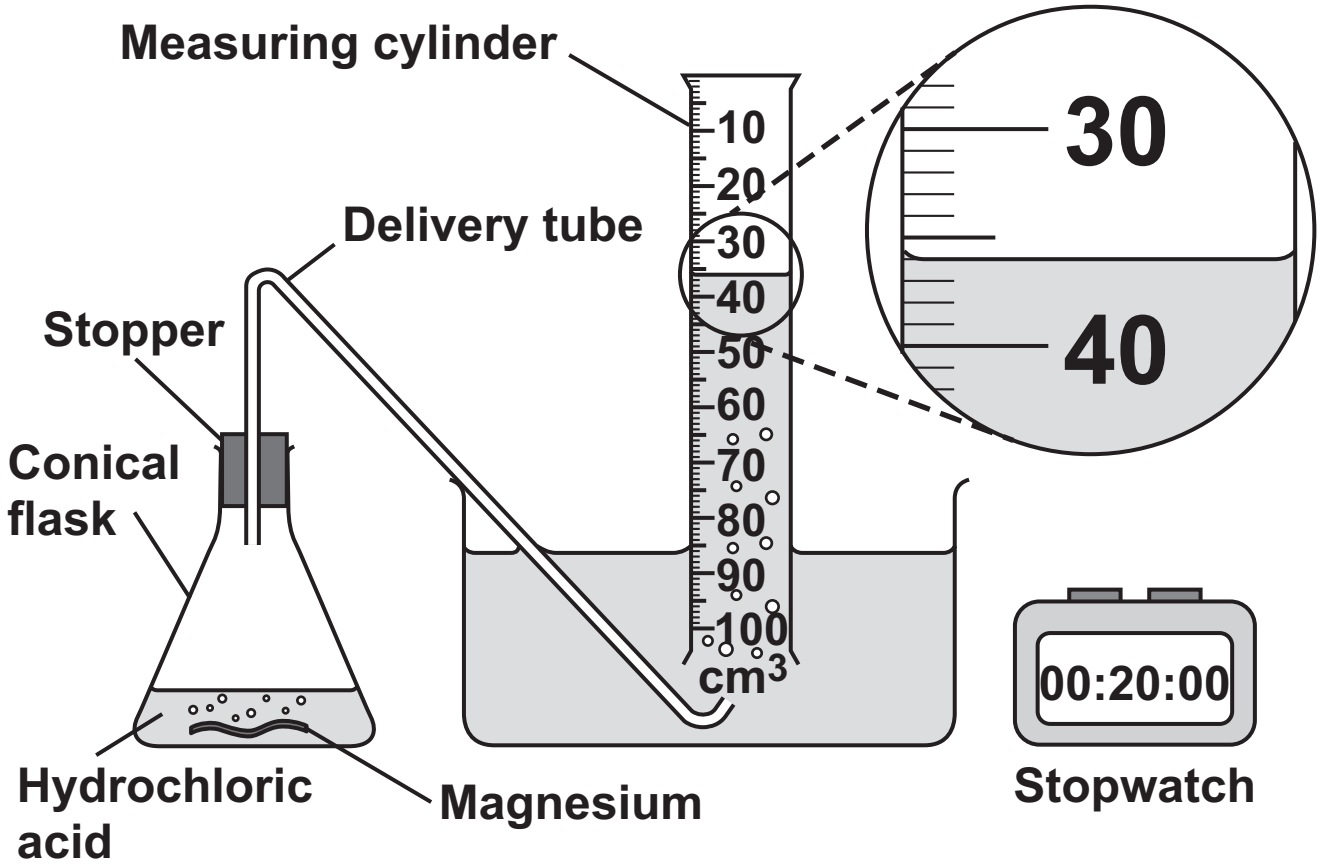

FIGURE 22

Magnesium reacts with hydrochloric acid.

A student investigated the effect of changing the hydrochloric acid concentration on the rate of this reaction.

FIGURE 22 shows the apparatus.

This is the method used.

1. **Add 50 cm^3 of hydrochloric acid to the conical flask.**

2. **Add a 3 cm strip of magnesium to the hydrochloric acid in the conical flask.**

3. **Fit the stopper and delivery tube to the top of the conical flask and start timing.**

4. **Record the volume of hydrogen gas collected in the measuring cylinder every 20 seconds for a total of 100 seconds.**

5 **Repeat steps 1 to 4 with a different concentration of hydrochloric acid.**

1 0 . 1

What volume of hydrogen gas has been collected in the measuring cylinder in FIGURE 22? [1 mark]

Volume = _____ cm^3

[Turn over]

1 0 . 2

The stopper and delivery tube were fitted to the conical flask in step 3.

Explain why the time taken to fit the stopper and delivery tube may cause an error in this investigation. [2 marks]

_____

_____

_____

_____

_____

FIGURE 23, on the opposite page, shows the results for one concentration of hydrochloric acid.

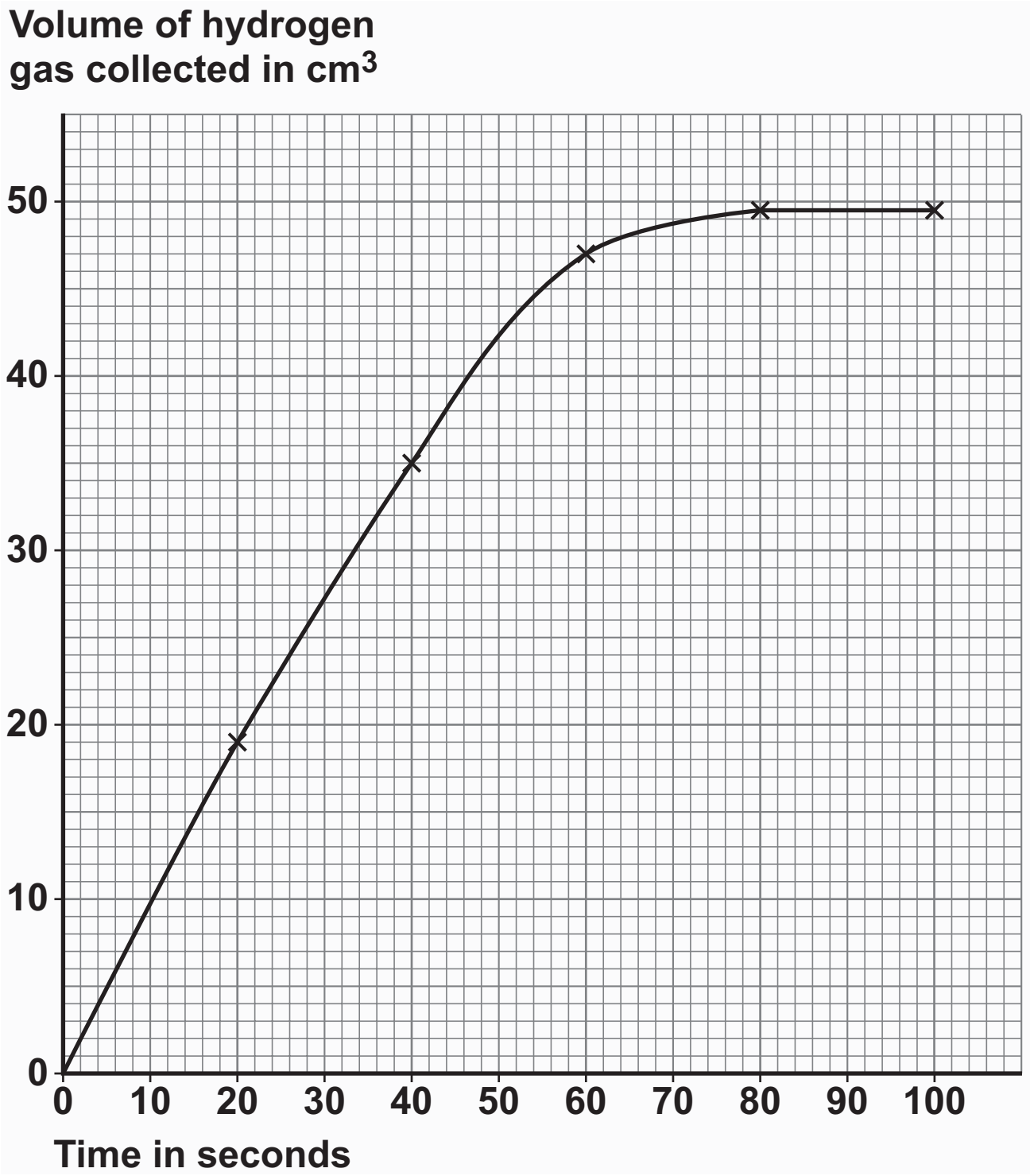

FIGURE 23

[Turn over]

1 0 . 3

Determine the time taken for the reaction to be complete.

Use FIGURE 23, on page 67. [1 mark]

Time taken = _____ s

1 0 . 4

The student repeated the method using a higher concentration of hydrochloric acid.

How would the line of best fit for a higher concentration of hydrochloric acid compare with the line of best fit on FIGURE 23? [1 mark]

Tick (✓) ONE box.

☐ **Initially the line of best fit would have a lower gradient.**

☐ **Initially the line of best fit would have the same gradient.**

☐ **Initially the line of best fit would have a higher gradient.**

1 0 . 5

Describe the test for hydrogen gas.

Give the result of the test. [2 marks]

Test _____

_____

_____

Result _____

_____

_____

7

[Turn over]

1 1

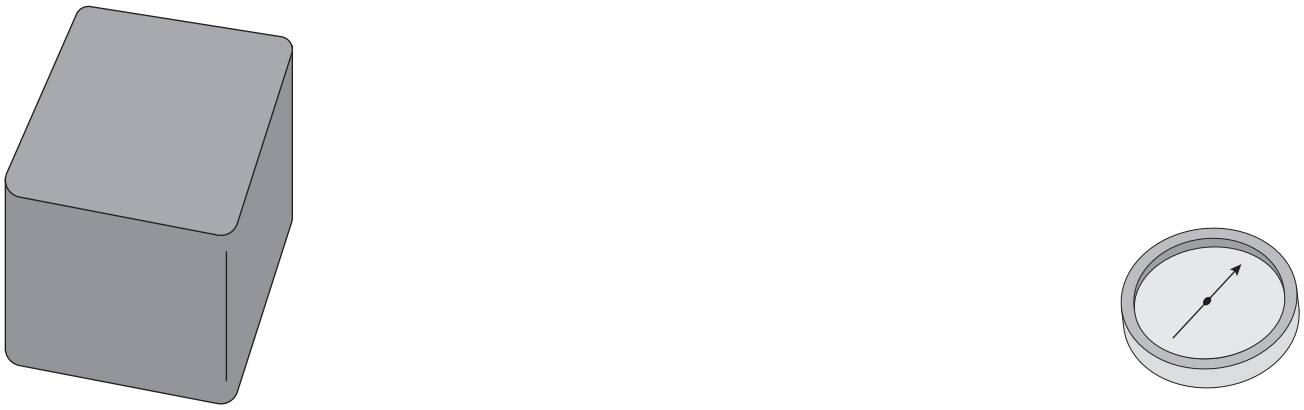

FIGURE 24

A student investigated magnetic fields.

FIGURE 24 shows a cube-shaped magnet and a magnetic compass.

1 1 . 1

Describe how the student could identify the poles of the magnet using the magnetic compass. [2 marks]

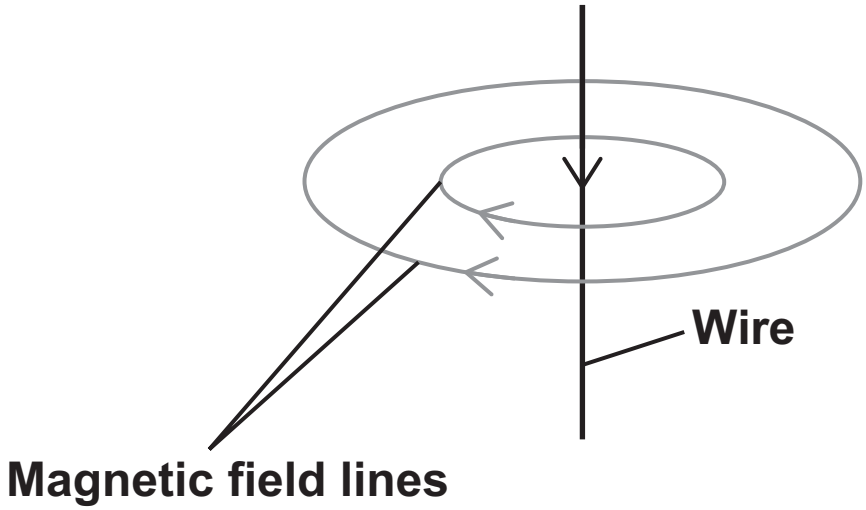

FIGURE 25

FIGURE 25 shows a wire with a current in it.

The arrow shows the direction of the current in the wire.

There is a magnetic field around the wire.

[Turn over]

1 1 . 2

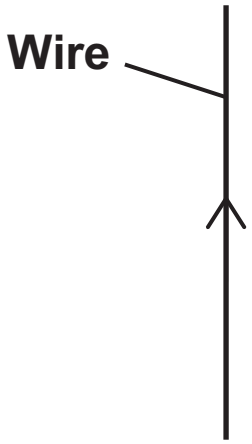

FIGURE 26

FIGURE 26 shows the wire when the current is in the opposite direction to FIGURE 25.

Complete FIGURE 26 to show the magnetic field around the wire. [1 mark]

1 1 . 3

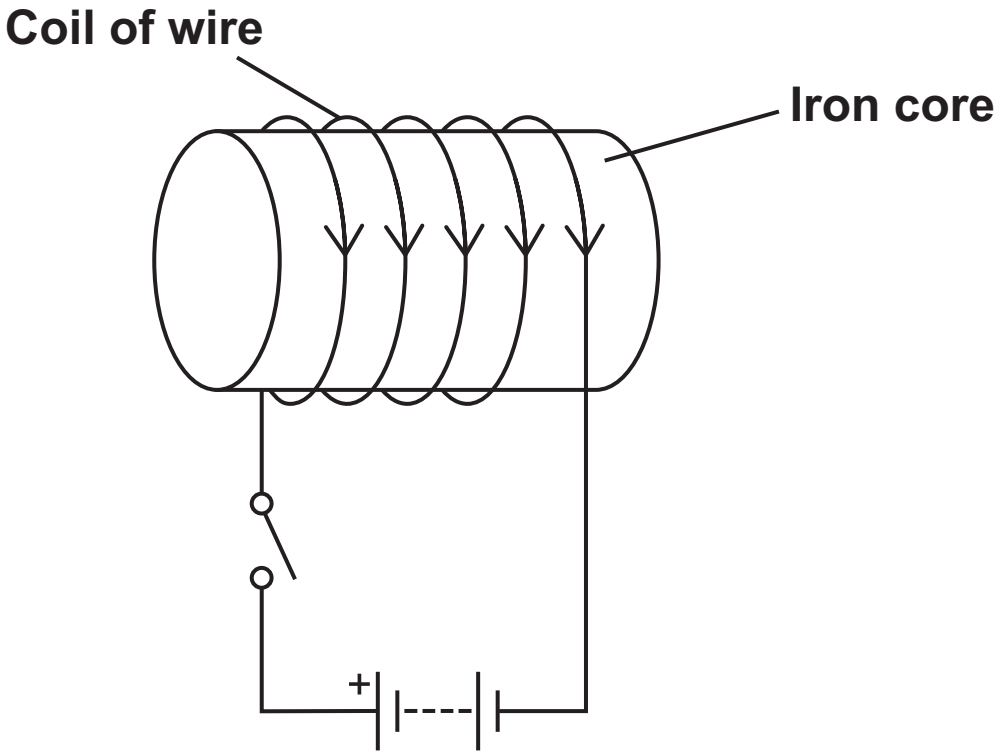

FIGURE 27

FIGURE 27 shows an electromagnet made from a coil of wire wrapped around an iron core.

When the switch is closed, there is a magnetic field around the electromagnet.

Label on FIGURE 27:

- **the north pole N**
- **the south pole S. [1 mark]**

[Turn over]

The student opened the switch and placed a paper clip near the electromagnet.

When the switch was closed, the paper clip accelerated towards the electromagnet.

Use the Physics Equations Sheet to answer questions 11.4 and 11.5.

1 1 . 4

Write down the equation which links acceleration (*a*), mass (*m*) and resultant force (*F*). [1 mark]

1 1 . 5

The initial resultant force on the paper clip was 4.8×10^{-3} N.

Calculate the initial acceleration of the paper clip.

mass of paper clip = 4.0×10^{-4} kg [3 marks]

Initial acceleration = _____ m/s^2

1 1 . 6

Explain why the acceleration of the paper clip changes as the paper clip moves towards the magnet. [2 marks]

10

END OF QUESTIONS

Additional page, if required.
Write the question numbers in the left-hand margin.

Additional page, if required.
Write the question numbers in the left-hand margin.

Additional page, if required.
Write the question numbers in the left-hand margin.

BLANK PAGE

BLANK PAGE

For Examiner's Use	
Question	Mark
1	
2	
3	
4	
5	
6	
7	
8	
9	
10	
11	
TOTAL	

Copyright information

For confidentiality purposes, all acknowledgements of third-party copyright material are published in a separate booklet. This booklet is published after each live examination series and is available for free download from www.aqa.org.uk.

Permission to reproduce all copyright material has been applied for. In some cases, efforts to contact copyright-holders may have been unsuccessful and AQA will be happy to rectify any omissions of acknowledgements. If you have any queries please contact the Copyright Team.

Copyright © 2022 AQA and its licensors. All rights reserved.