A

AQA

Surname _____

Forename(s) _____

Centre Number _____

Candidate Number _____

Candidate Signature _____

I declare this is my own work.

A-level
PSYCHOLOGY

Paper 2 Psychology in context

7182/2

Thursday 25 May 2023 Afternoon

Time allowed: 2 hours

At the top of the page, write your surname and forename(s), your centre number, your candidate number and add your signature.

[Turn over]

JUN237182201

MATERIALS

For this paper you may use:

- **a calculator.**

INSTRUCTIONS

- **Use black ink or black ball-point pen.**
- **Answer ALL questions.**
- **You must answer the questions in the spaces provided. Do NOT write on blank pages.**
- **If you need extra space for your answer(s), use the lined pages at the end of this book. Write the question number against your answer(s).**
- **Do all rough work in this book. Cross through any work you do not want to be marked.**

INFORMATION

- **The marks for questions are shown in brackets.**
- **The maximum mark for this paper is 96.**
- **Questions should be answered in continuous prose. You will be assessed on your ability to:**
  – use good English
  – organise information clearly
  – use specialist vocabulary where appropriate.

DO NOT TURN OVER UNTIL TOLD TO DO SO

SECTION A

APPROACHES IN PSYCHOLOGY

Answer ALL questions in this section.

Only ONE answer per question is allowed.

For each question completely fill in the circle alongside the appropriate answer.

CORRECT METHOD

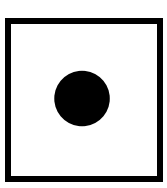

WRONG METHODS

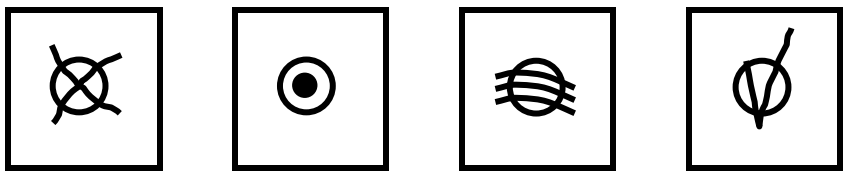

If you want to change your answer you must cross out your original answer as shown.

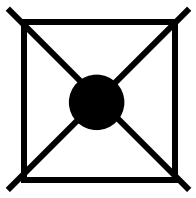

If you wish to return to an answer previously crossed out, ring the answer you now wish to select as shown.

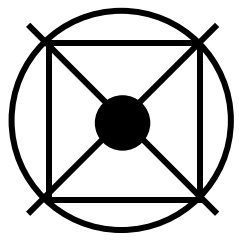

[Turn over]

0 1

Which of the following statements is correct according to the psychodynamic approach?

Shade ONE circle only. [1 mark]

- ○ **A** The ego is present at birth.
- ○ **B** The id is based on the morality principle.
- ○ **C** The id is part of the unconscious mind.
- ○ **D** The superego mediates between the demands of the id and ego.

0 2

State ONE assumption of the cognitive approach. [1 mark]

[Turn over]

Steph and Georgie are both working mothers.

Steph enjoys being challenged at work. Steph's daughter listens to her mother's colleagues praising and admiring Steph's work and sees the awards she has been presented with in recognition of her effort. Steph's daughter is an enthusiastic student who is keen to be challenged at school.

Georgie hates her job. Her daughter has heard her boss shout at her down the phone for missing deadlines and sees how tired Georgie is after staying up late working. Georgie's daughter feels anxious when she is given difficult work and does not want to go to school.

0 3

How might vicarious reinforcement explain the different attitudes of Steph's and Georgie's daughters to their schoolwork? [4 marks]

0 4

Explain ONE strength AND ONE limitation of using social learning theory to explain the different attitudes of Steph's and Georgie's daughters.
[6 marks]

0 5

In what ways might the biological approach explain the different attitudes of Steph's and Georgie's daughters to their schoolwork? [4 marks]

0 6

Outline and briefly discuss cognitive neuroscience. [8 marks]

[Turn over]

[Turn over]

24

SECTION B

BIOPSYCHOLOGY

Answer ALL questions in this section.

Biological rhythms are influenced by endogenous pacemakers and exogenous zeitgebers.

0 7

Outline the difference between endogenous pacemakers and exogenous zeitgebers. Use examples in your answer. [2 marks]

[Turn over]

Xavier was cycling to school when he fell off his bike into the road. A teacher saw a car swerve, narrowly missing Xavier. The teacher checked Xavier was safe and asked him what had happened.

Xavier could hardly speak; his heart was pounding, and his mouth was dry. He felt sick and his hands were shaking. It took Xavier 20 minutes to feel calm again.

0	8

Outline the fight or flight response and use this to explain what Xavier was experiencing. [6 marks]

BLANK PAGE

[Turn over]

Xavier was not wearing a helmet. The teacher told him how lucky he was not to have suffered brain damage. She told him about a man who had been cycling without a helmet. He had fallen off his bicycle and now found it difficult to produce speech.

Xavier laughed and said, "I am young. If I had an accident, my brain would just recover on its own and get me back to normal."

0	9

Discuss research into plasticity and functional recovery of the brain after trauma. Refer to the views of the teacher and Xavier in your answer. [16 marks]

You may use this space to plan your answer.

[Turn over]

[Turn over]

24

BLANK PAGE

[Turn over]

SECTION C

RESEARCH METHODS

Answer ALL questions in this section.

A psychologist wanted to investigate whether exercise would affect stress levels in 15-year-olds. Previous research into the effects of exercise on stress in teenagers had shown that exercise decreased stress levels.

The psychologist decided to use a repeated measures design to investigate the effects of exercise on stress levels in 20 15-year-old students. All the students were approaching their end-of-year exams.

For CONDITION A, students were required to complete a 2 km run during their morning breaktime each school day for one week.

In CONDITION B, students continued their normal activities in the playground during their morning breaktime each school day for one week.

At the end of each week of the investigation, for both CONDITION A and CONDITION B, each student was asked to rate their levels of stress on a rating scale of 1–10, where the higher the self-reported rating the greater the stress levels.

[Turn over]

1 0

Which of the following types of hypothesis is NOT appropriate for the psychologist to use in their study?

Shade ONE circle only. [1 mark]

- ○ **A Directional hypothesis**
- ○ **B Non-directional hypothesis**
- ○ **C Null hypothesis**
- ○ **D One-tailed hypothesis**

1 1

Explain why a repeated measures design was more appropriate than an independent groups design in this study. [2 marks]

[Turn over]

To improve the validity of the findings, the psychologist counterbalanced the students across the experimental conditions.

1	2

Describe how the psychologist could have counterbalanced the students across the experimental conditions.
[3 marks]

[Turn over]

Students self-reported their stress levels on a scale of 1–10.

1	3

Explain how this might have affected the validity of the data collected. [4 marks]

1 4

Explain ONE strength AND ONE limitation of collecting quantitative data in this study. [4 marks]

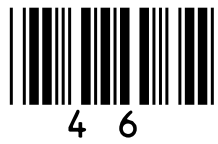

The psychologist calculated the median and range of stress ratings after each condition. This data is presented in TABLE 1.

TABLE 1

Median and range of stress ratings reported in each experimental condition

	CONDITION A (2 km breaktime run)	CONDITION B (normal breaktime activities)
Median stress levels	5	6.5
Range	6	3

1 5

What do the median and range values presented in TABLE 1 suggest about the students' stress ratings after each condition? Justify your answer.
[4 marks]

1 6

Explain ONE limitation of using the range to represent the spread of stress ratings. [4 marks]

[Turn over]

A Wilcoxon test was used to determine whether differences in stress ratings were significant. The psychologist used a 0.01 level of significance.

1	7

Explain what it would mean if the results in the above study were significant at the 0.01 level. [2 marks]

The psychologist found that the difference was NOT significant at the 0.01 level.

The psychologist was concerned that there might have been a type II error.

1 8

Explain what is meant by a type II error in the context of this study. [2 marks]

1 9

Suggest ONE way the psychologist could reduce the chance of a type II error. [1 mark]

BLANK PAGE

[Turn over]

Your psychology teacher has read about the beneficial effects of exercise.

She asks you to design a study to see if there is a correlation between time spent swimming and anxiety levels in A-level psychology students.

You need to select a sample of 20 participants using random or stratified sampling.

2	0

Explain how a sample of 20 participants could be selected for your study using either random or stratified sampling.

Outline ONE strength of the sampling method you have selected. [4 marks]

Your teacher tells you NOT to use self-report to measure anxiety levels and tells you to use a different way of measuring anxiety.

2	1

Suggest how you could measure the co-variables, time spent swimming and anxiety levels, for your study. [4 marks]

Co-variable 1 _____

_____

_____

_____

_____

_____

Co-variable 2 _____

_____

_____

_____

_____

_____

_____

[Turn over]

2 2

Suggest an appropriate statistical test that could be used to analyse the data in your study and explain TWO reasons for your choice in the context of your study. [5 marks]

[Turn over]

2 3

Briefly explain ONE reason why research should be peer reviewed. [2 marks]

2 4

Identify TWO ethical issues in the design and conduct of psychological research.

In EACH case, explain how the issue you have identified could be dealt with.
[6 marks]

END OF QUESTIONS

48

Additional page, if required.

Write the question numbers in the left-hand margin.

Additional page, if required.

Write the question numbers in the left-hand margin.

Additional page, if required.

Write the question numbers in the left-hand margin.

BLANK PAGE

For Examiner's Use	
Section	Mark
A	
B	
C	
TOTAL	

Copyright information

For confidentiality purposes, all acknowledgements of third-party copyright material are published in a separate booklet. This booklet is published after each live examination series and is available for free download from www.aqa.org.uk.

Permission to reproduce all copyright material has been applied for. In some cases, efforts to contact copyright-holders may have been unsuccessful and AQA will be happy to rectify any omissions of acknowledgements. If you have any queries please contact the Copyright Team.

Copyright © 2023 AQA and its licensors. All rights reserved.